Creating Clocks Name:

Draw the hour and minute hand on the clock so it represents the time shown.

1)

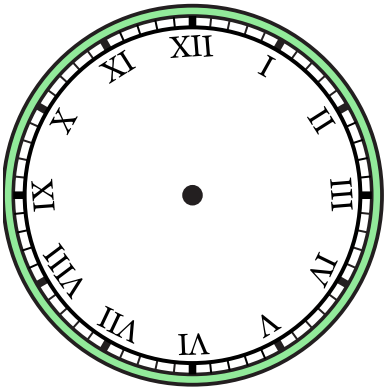

10:00

2) 1:30

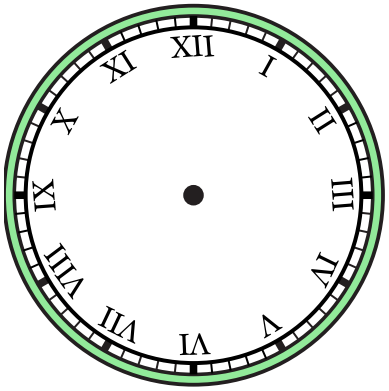

3) 6:30

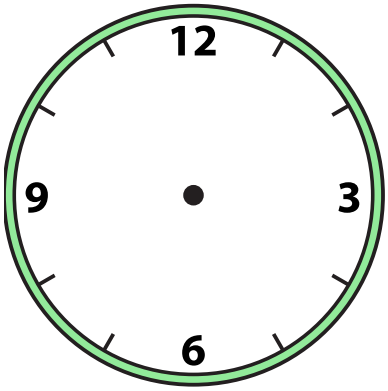

4) 5:00

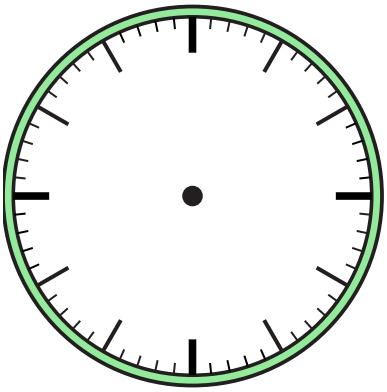

5) 7:30

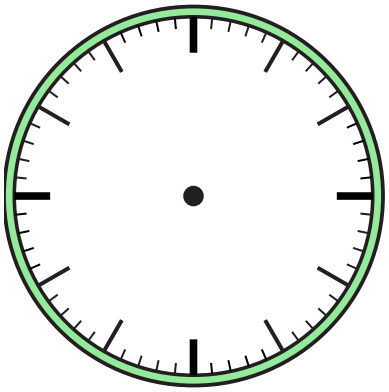

6) 2:30

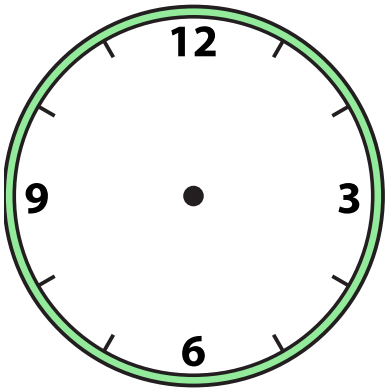

7)

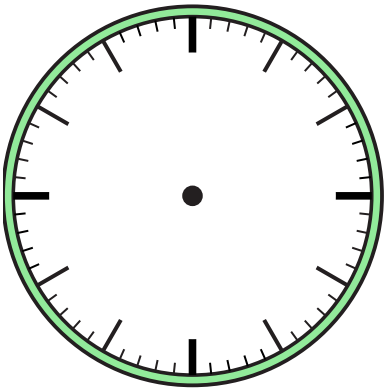

11:00

8)

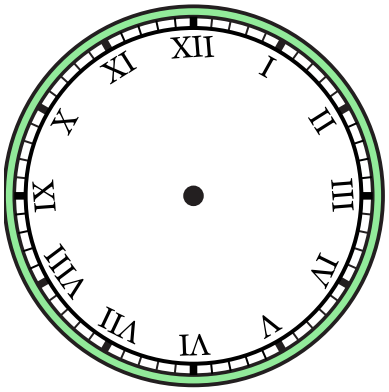

12:30

9) 9:00

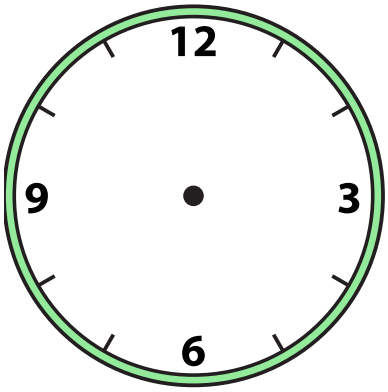

1-9	89	78	67	56	44	33	22	11	0

Draw the hour and minute hand on the clock so it represents the time shown.

1)

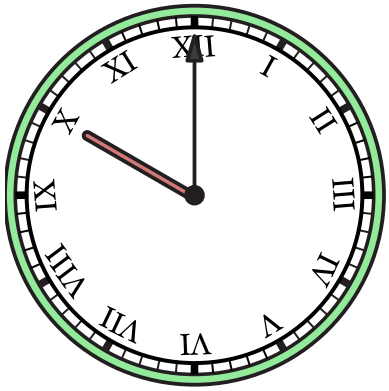

10:00

2) 1:30

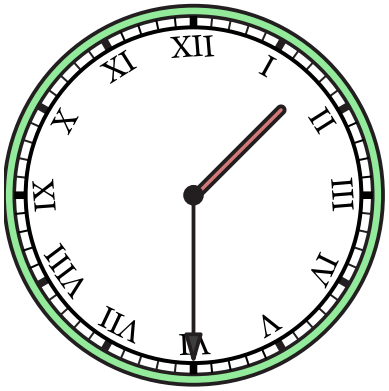

3) 6:30

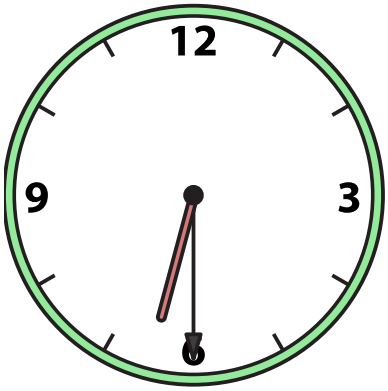

4) 5:00

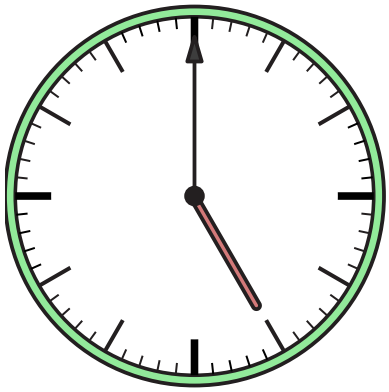

5) 7:30

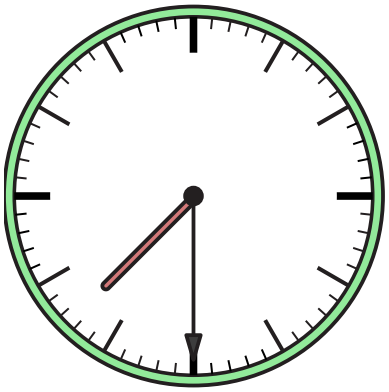

6) 2:30

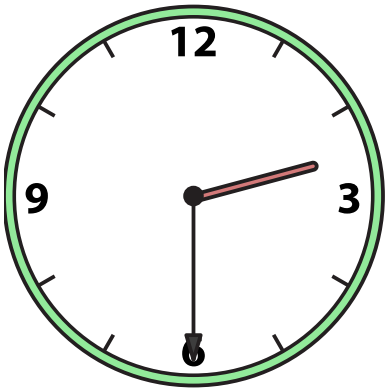

7)

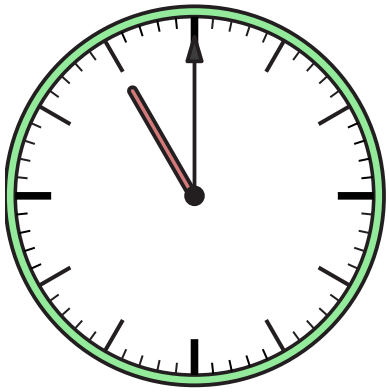

11:00

8)

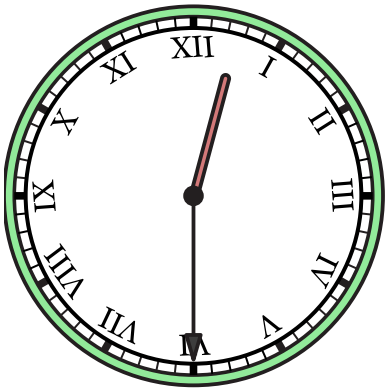

12:30

9) 9:00

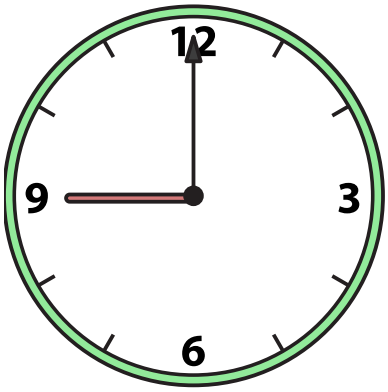

1-9	89	78	67	56	44	33	22	11	0