Creating Clocks Name:

Draw the hour and minute hand on the clock so it represents the time shown.

1) 4:15

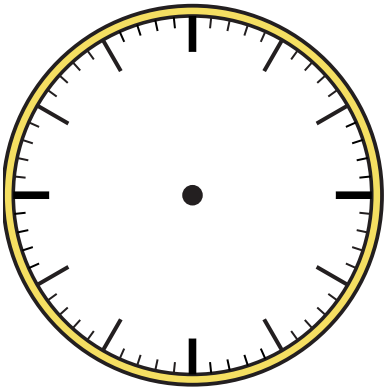

2)

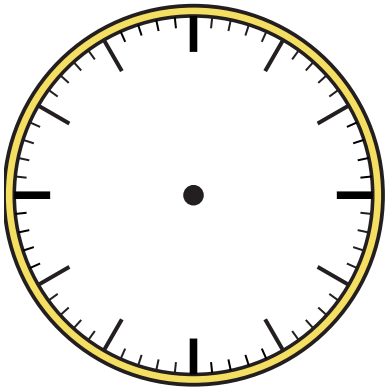

11:00

3) 1:15

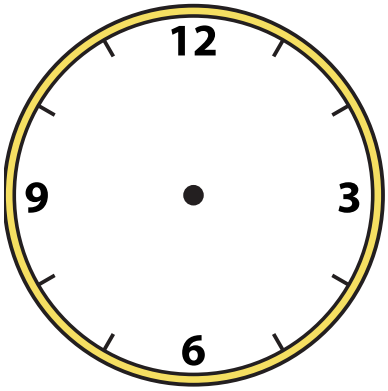

4) 6:45

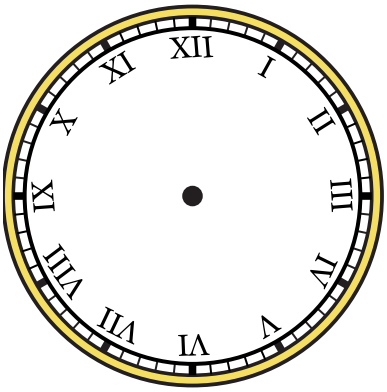

5) 6:15

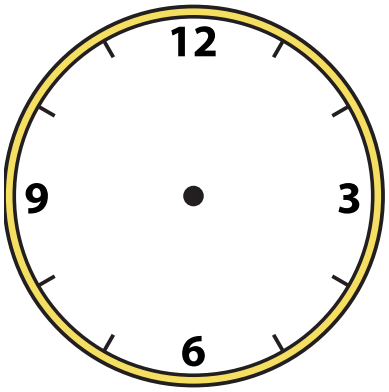

6)

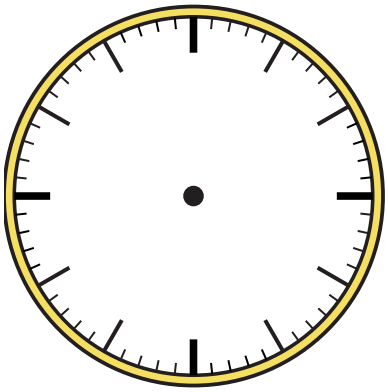

12:30

7) 7:30

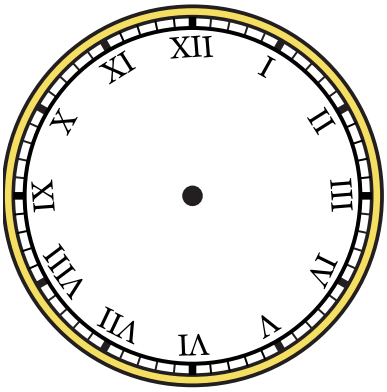

8) 6:30

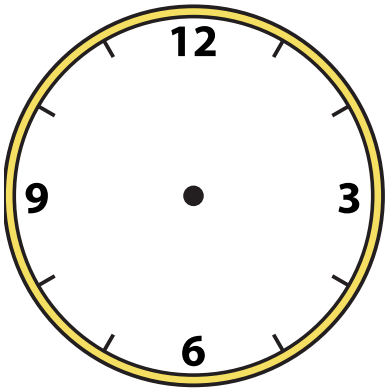

9) 7:00

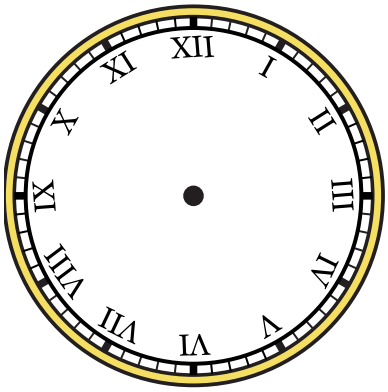

Creating Clocks Name: **Answer Key**

Draw the hour and minute hand on the clock so it represents the time shown.

1) 4:15

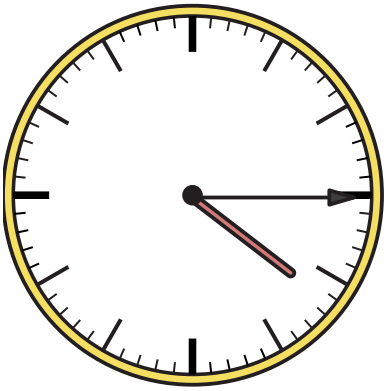

2)

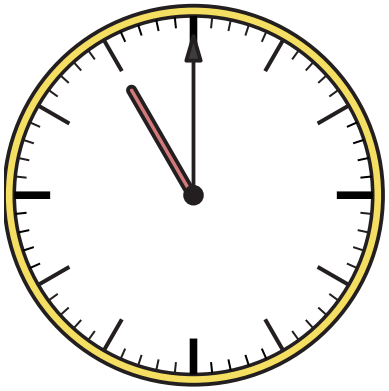

11:00

3) 1:15

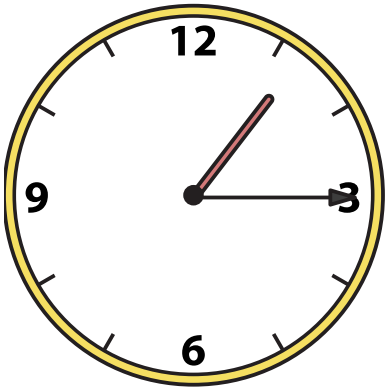

4) 6:45

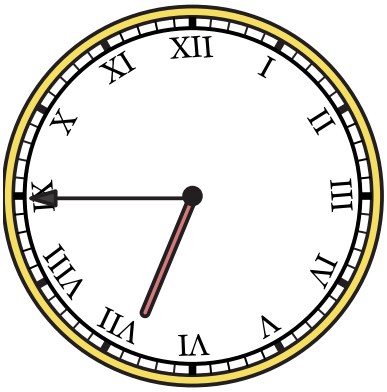

5) 6:15

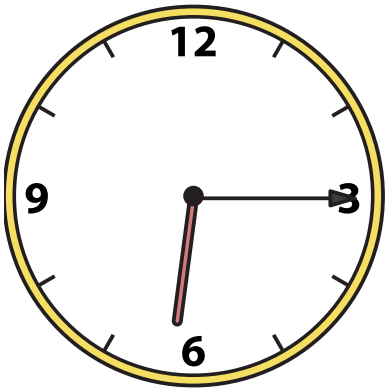

6)

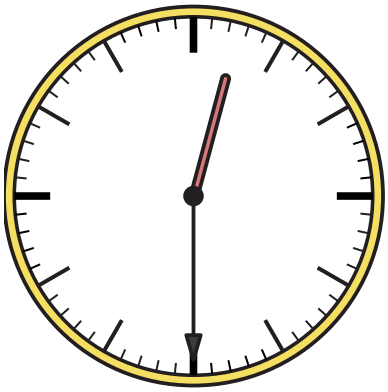

12:30

7) 7:30

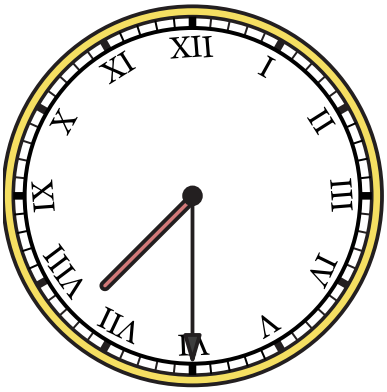

8) 6:30

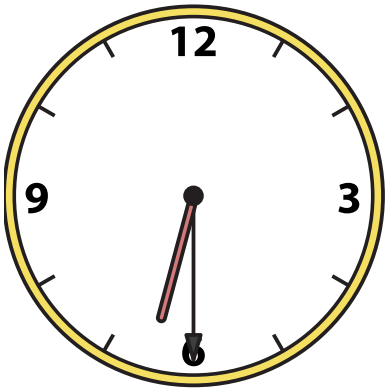

9) 7:00

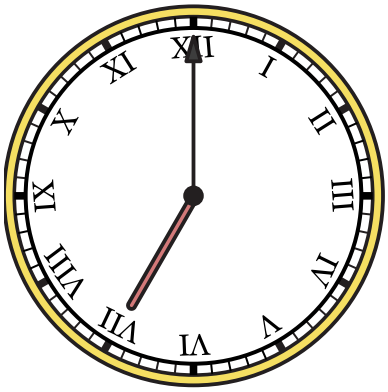