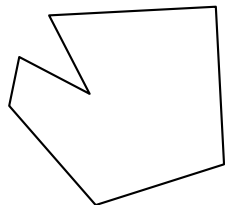


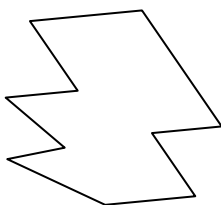


Identify the type of shape shown.

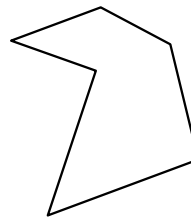
1)



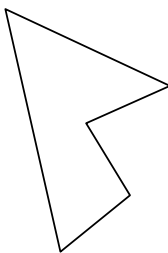
2)



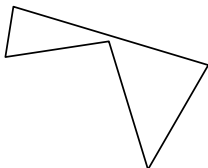
3)



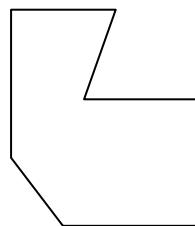
4)




5)



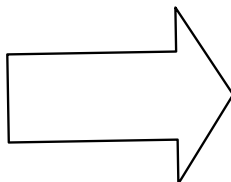
6)



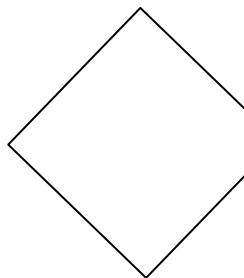
7)



8)



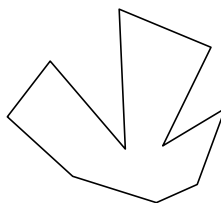
9)



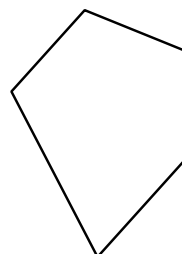
10)



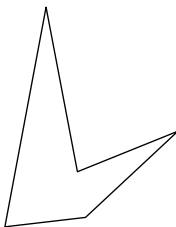
11)



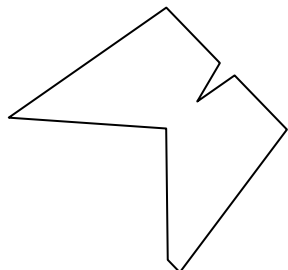
12)




13)



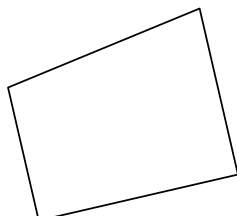
14)



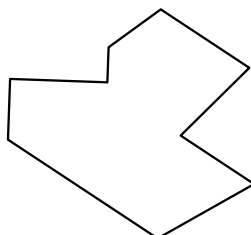
15)




16)



17)



18)



Answers

1. _____

2. _____

3. _____

4. _____

5. _____

6. _____

7. _____

8. _____

9. _____

10. _____

11. _____

12. _____

13. _____

14. _____

15. _____

16. _____

17. _____

18. _____

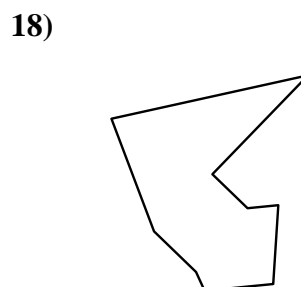
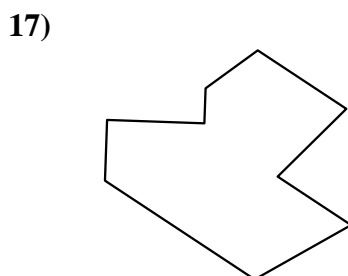
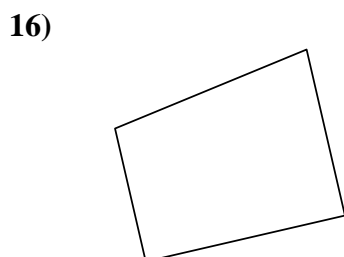

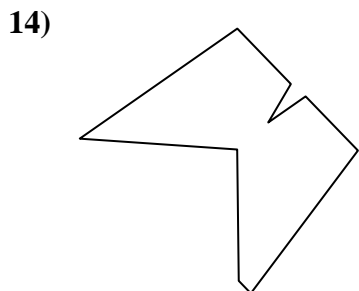

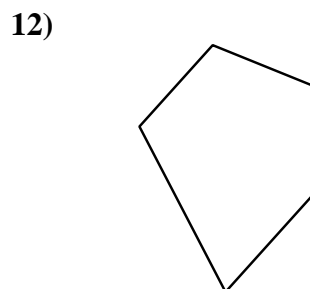
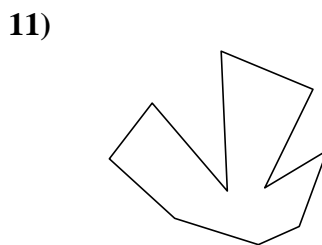
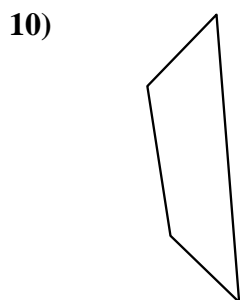
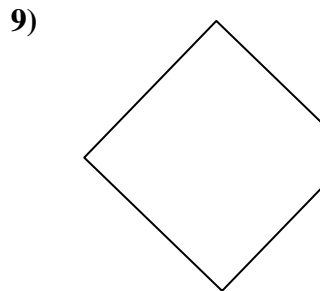
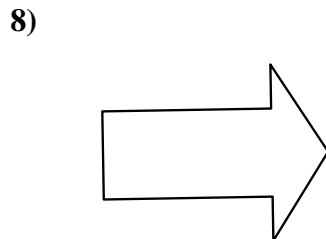
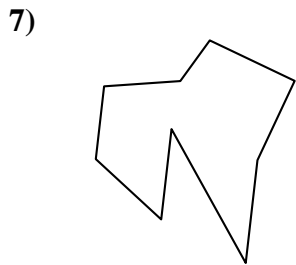
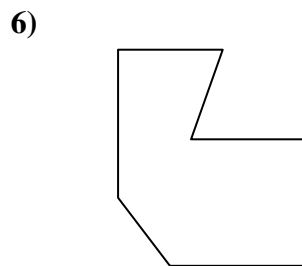
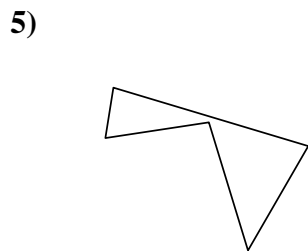
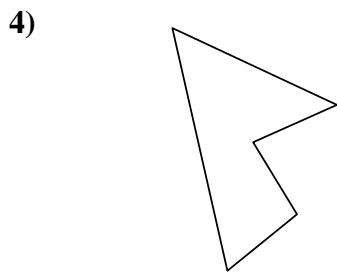
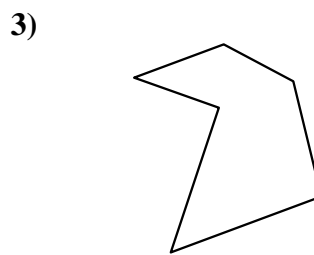

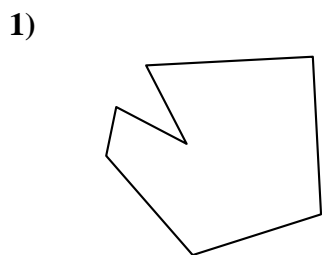
19. _____

20. _____

21. _____



Identify the type of shape shown.



Answers

1. heptagon

2. decagon

3. hexagon

4. pentagon

5. pentagon

6. heptagon

7. nonagon

8. heptagon

9. pentagon

10. quadrilateral

11. decagon

12. pentagon

13. pentagon

14. nonagon

15. octagon

16. quadrilateral

17. nonagon

18. nonagon

19. octagon

20. quadrilateral

21. octagon