Drawing Scaled Rectangles Name:

Draw each rectangle to the scale shown and determine the new dimensions.

1)

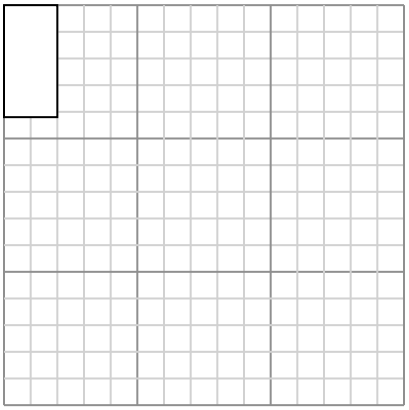

The rectangle below has the dimensions: 2×4.2

Create another rectangle that is scaled to 9 times the size of the current rectangle.

2)

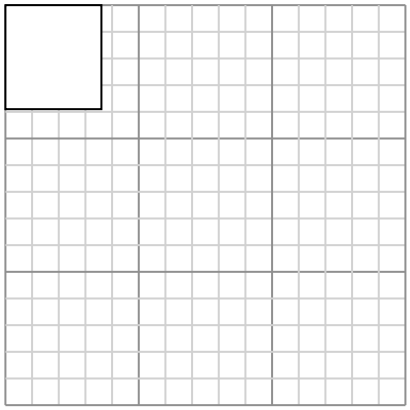

The rectangle below has the dimensions: 3.6×3.9

Create another rectangle that is scaled to 9 times the size of the current rectangle.

3)

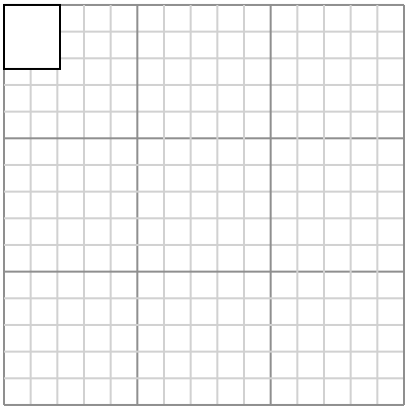

The rectangle below has the dimensions: 2.1×2.4

Create another rectangle that is scaled to 16 times the size of the current rectangle.

4)

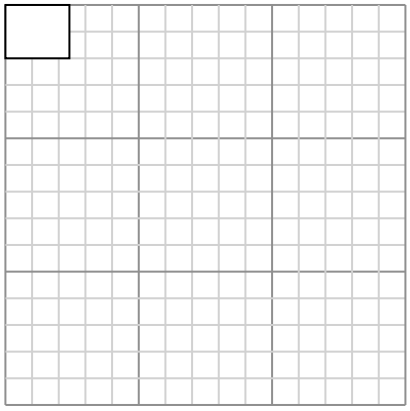

The rectangle below has the dimensions: 2.4×2

Create another rectangle that is scaled to 9 times the size of the current rectangle.

5)

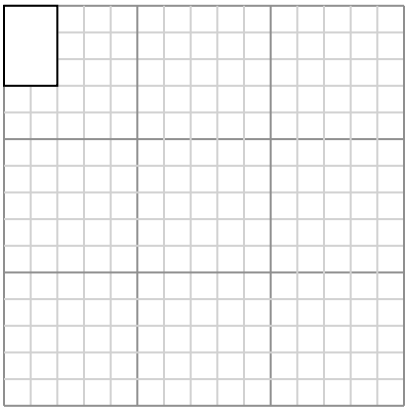

The rectangle below has the dimensions: 2×3

Create another rectangle that is scaled to 16 times the size of the current rectangle.

6)

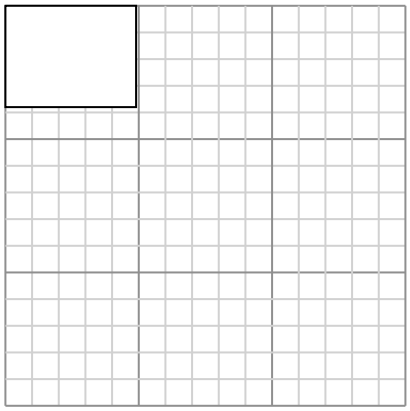

The rectangle below has the dimensions: 4.9×3.8

Create another rectangle that is scaled to 9 times the size of the current rectangle.

Answers

1. _____
2. _____
3. _____
4. _____
5. _____
6. _____

1-6	83	67	50	33	17	0

Drawing Scaled Rectangles

Name: **Answer Key**

Draw each rectangle to the scale shown and determine the new dimensions.

1)

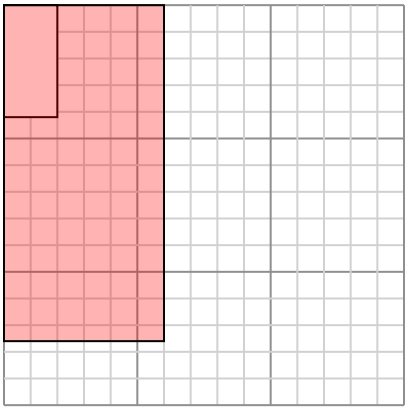

The rectangle below has the dimensions: 2×4.2

Create another rectangle that is scaled to 9 times the size of the current rectangle.

2)

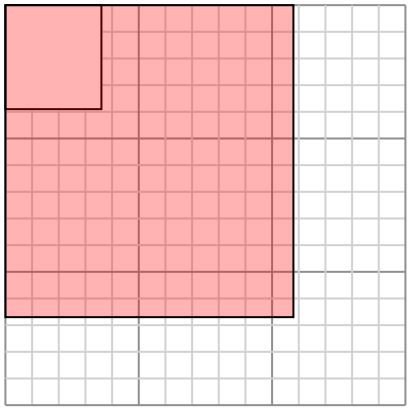

The rectangle below has the dimensions: 3.6×3.9

Create another rectangle that is scaled to 9 times the size of the current rectangle.

3)

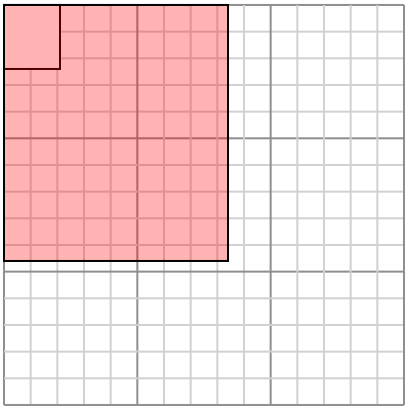

The rectangle below has the dimensions: 2.1×2.4

Create another rectangle that is scaled to 16 times the size of the current rectangle.

4)

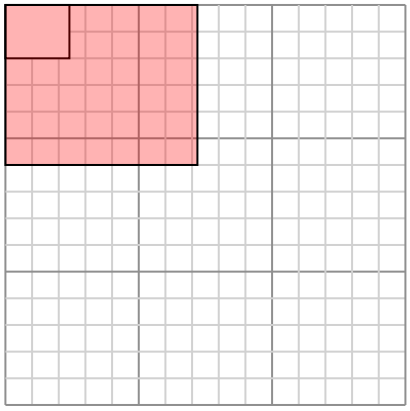

The rectangle below has the dimensions: 2.4×2

Create another rectangle that is scaled to 9 times the size of the current rectangle.

5)

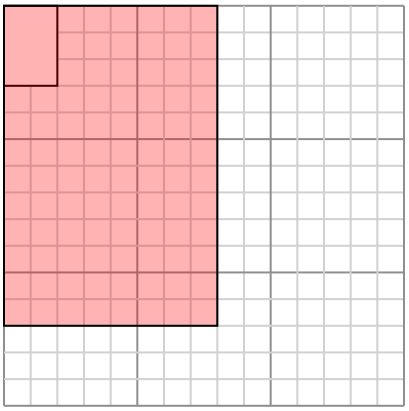

The rectangle below has the dimensions: 2×3

Create another rectangle that is scaled to 16 times the size of the current rectangle.

6)

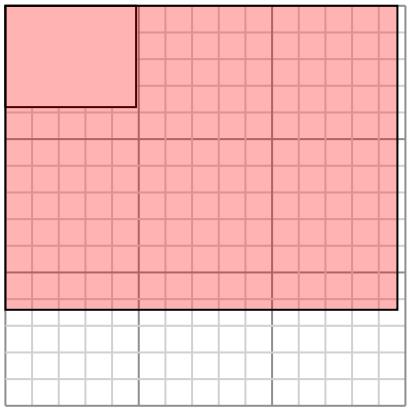

The rectangle below has the dimensions: 4.9×3.8

Create another rectangle that is scaled to 9 times the size of the current rectangle.

Answers

1. **6×12.6**
2. **10.8×11.7**
3. **8.4×9.6**
4. **7.2×6**
5. **8×12**
6. **14.7×11.4**

1-6	83	67	50	33	17	0