Reading a Pie Graph

Name:

Use the graph to solve.

Favorite Game Character

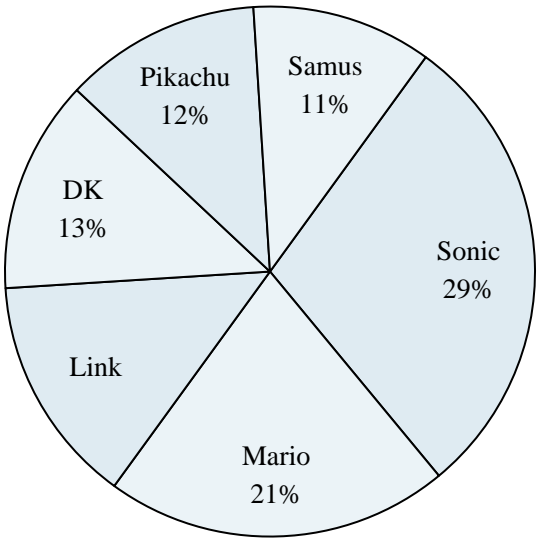

1) What percent of people said either DK or Mario was their favorite?

2) Which character was the most popular?

3) What percent of people said Link was their favorite?

4) Which two characters did about half the people say was their favorite?

5) Which character was the least popular?

Favorite Disney Movie

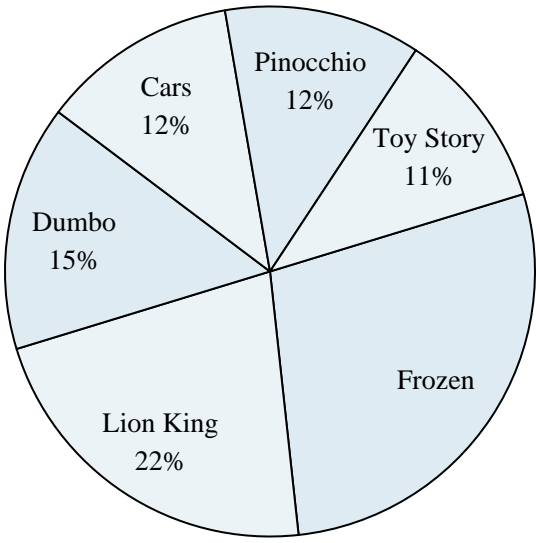

6) Which movie was the most popular?

7) Which two movies did about half the people say was their favorite?

8) Which movie was the least popular?

9) What percent of people said Frozen was their favorite?

10) What percent of people said either Cars or Toy Story was their favorite?

Answers

1. _____
2. _____
3. _____
4. _____
5. _____
6. _____
7. _____
8. _____
9. _____
10. _____

1-10	90	80	70	60	50	40	30	20	10	0

Reading a Pie Graph

Name: **Answer Key**

Use the graph to solve.

Favorite Game Character

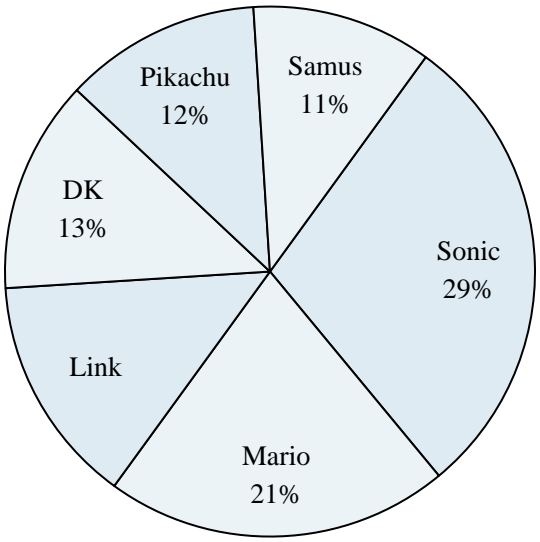

1) What percent of people said either DK or Mario was their favorite?

2) Which character was the most popular?

3) What percent of people said Link was their favorite?

4) Which two characters did about half the people say was their favorite?

5) Which character was the least popular?

Favorite Disney Movie

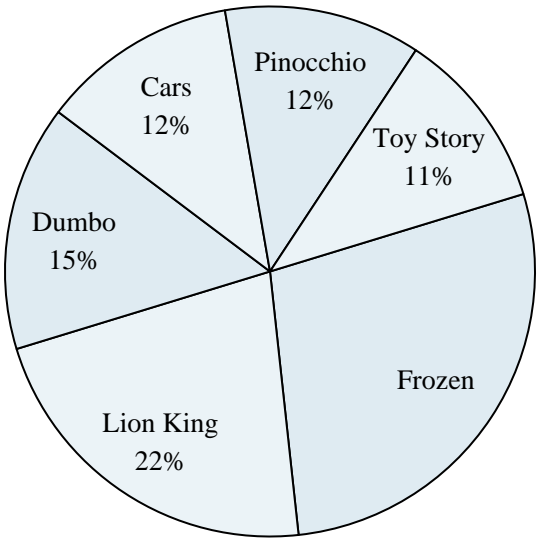

6) Which movie was the most popular?

7) Which two movies did about half the people say was their favorite?

8) Which movie was the least popular?

9) What percent of people said Frozen was their favorite?

10) What percent of people said either Cars or Toy Story was their favorite?

Answers

1. **34%**
2. **Sonic**
3. **14%**
4. **Sonic & Mario**
5. **Samus**
6. **Frozen**
7. **Frozen & Lion King**
8. **Toy Story**
9. **28%**
10. **23%**

1-10	90	80	70	60	50	40	30	20	10	0