Determining Spinner Percent Chance

Name:

Solve each problem. Round your answer to the nearest tenth.

1)

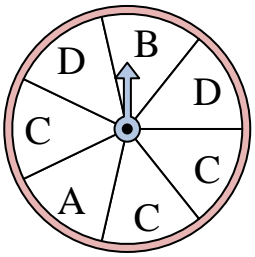

The spinner has a _____% chance of landing on a D.

2)

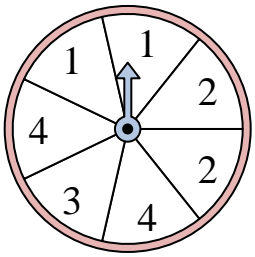

The spinner has a _____% chance of landing on a 3.

3)

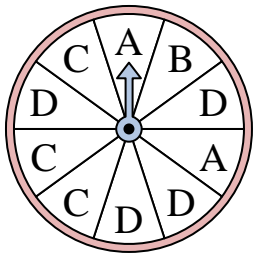

The spinner has a _____% chance of landing on a B.

4)

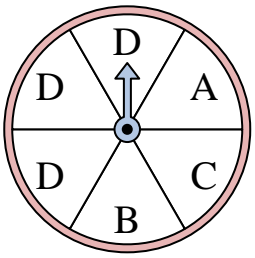

The spinner has a _____% chance of landing on a B.

5)

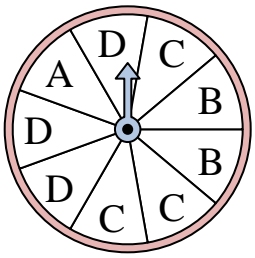

The spinner has a _____% chance of landing on a C.

6)

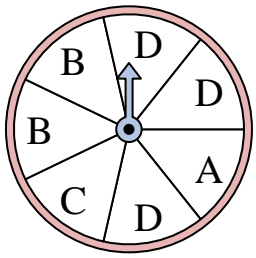

The spinner has a _____% chance of landing on a B.

7)

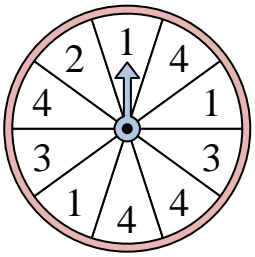

The spinner has a _____% chance of landing on a 4.

8)

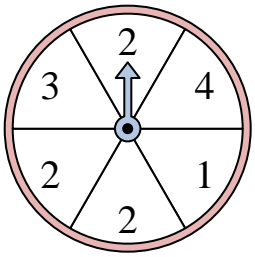

The spinner has a _____% chance of landing on a 1.

9)

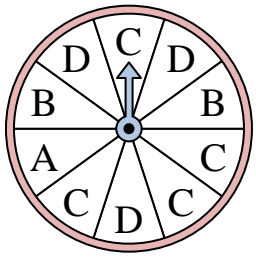

The spinner has a _____% chance of landing on a C.

10)

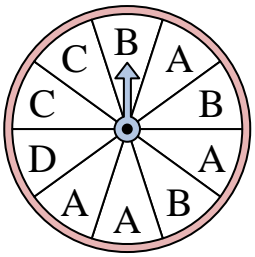

The spinner has a _____% chance of landing on a D.

11)

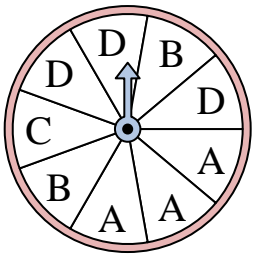

The spinner has a _____% chance of landing on a B.

12)

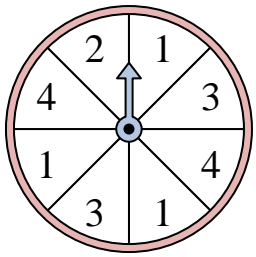

The spinner has a _____% chance of landing on a 4.

Answers

1. _____
2. _____
3. _____
4. _____
5. _____
6. _____
7. _____
8. _____
9. _____
10. _____
11. _____
12. _____

1-10	92	83	75	67	58	50	42	33	25	17
11-12	8	0								

Determining Spinner Percent Chance

Name: **Answer Key**

Solve each problem. Round your answer to the nearest tenth.

1)

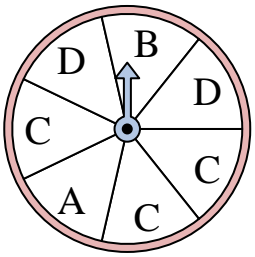

The spinner has a _____% chance of landing on a D.

2)

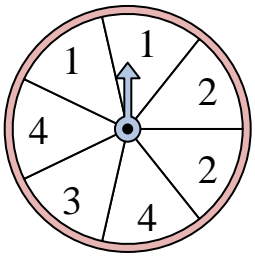

The spinner has a _____% chance of landing on a 3.

3)

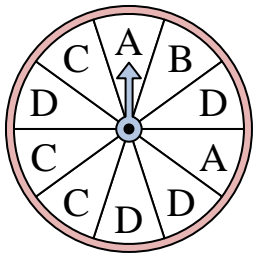

The spinner has a _____% chance of landing on a B.

4)

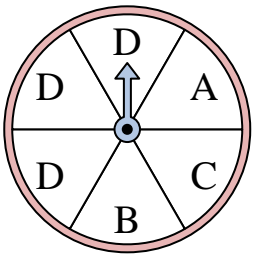

The spinner has a _____% chance of landing on a B.

5)

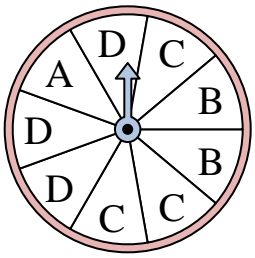

The spinner has a _____% chance of landing on a C.

6)

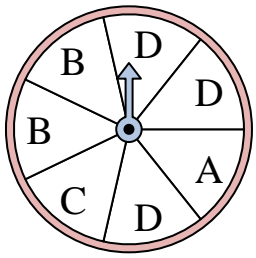

The spinner has a _____% chance of landing on a B.

7)

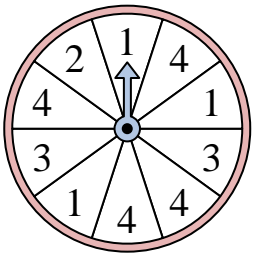

The spinner has a _____% chance of landing on a 4.

8)

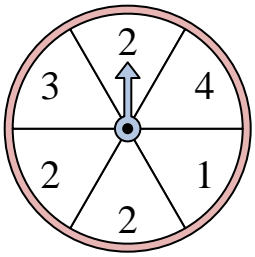

The spinner has a _____% chance of landing on a 1.

9)

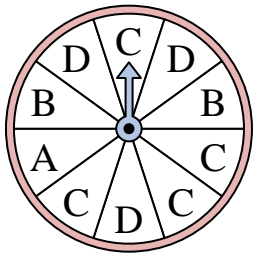

The spinner has a _____% chance of landing on a C.

10)

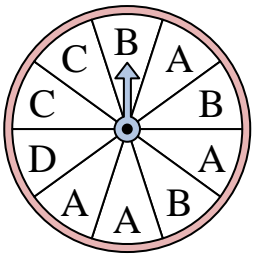

The spinner has a _____% chance of landing on a D.

11)

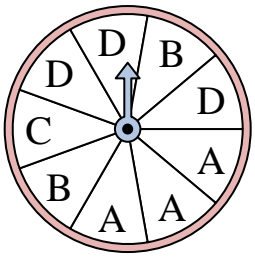

The spinner has a _____% chance of landing on a B.

12)

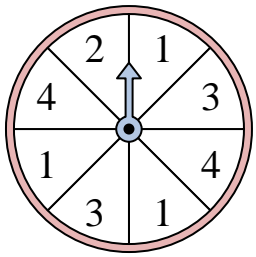

The spinner has a _____% chance of landing on a 4.

Answers

1. 28.6
2. 14.3
3. 10
4. 16.7
5. 33.3
6. 28.6
7. 40
8. 16.7
9. 40
10. 10
11. 22.2
12. 25

1-10	92	83	75	67	58	50	42	33	25	17
11-12	8	0								