





Express each set as a multiplication problem.



Answers

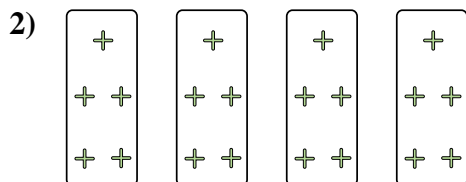
Ex. $5 \times 8 = 40$



1. _____

2. _____


3. _____



4. _____

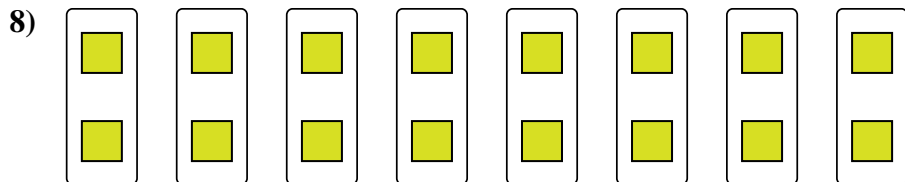
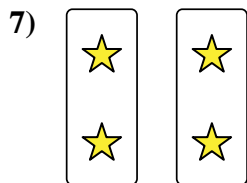
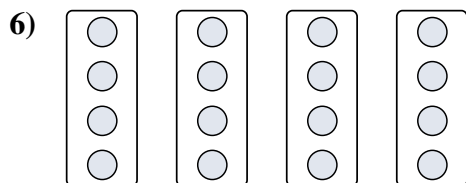
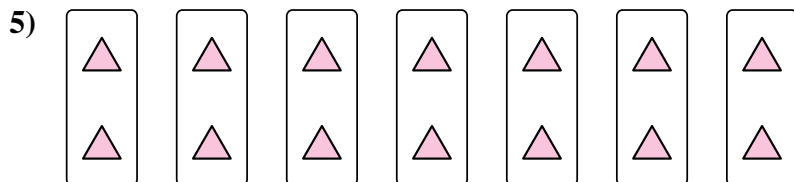
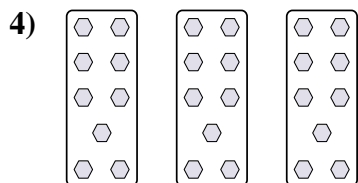
5. _____

6. _____




7. _____

8. _____






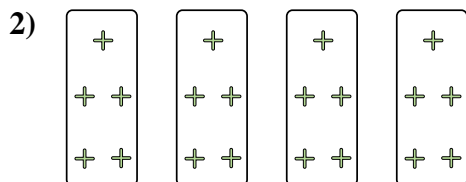
Express each set as a multiplication problem.



Ex. 5 × 8 = 40




1. 10 × 5 = 50



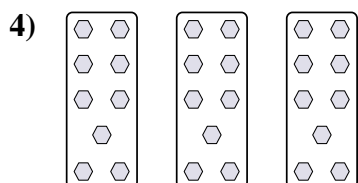
2. 4 × 5 = 20

3. 2 × 8 = 16



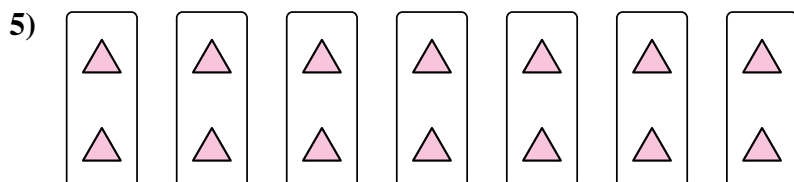
4. 3 × 9 = 27

5. 7 × 2 = 14

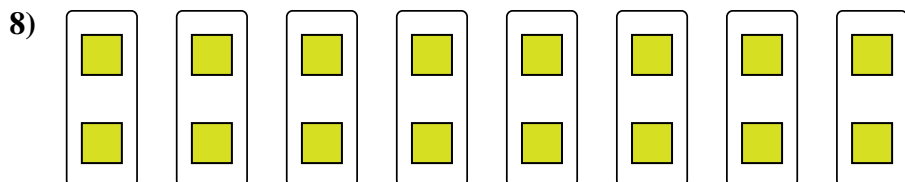

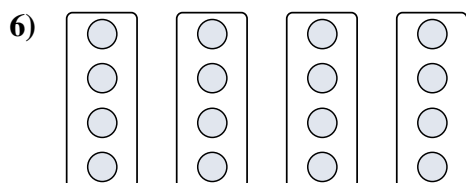


6. 4 × 4 = 16

7. 2 × 2 = 4



8. 8 × 2 = 16



Answers