# Rewriting Multiplication Problems

Name:

**Express each set as a multiplication problem.**

Ex) 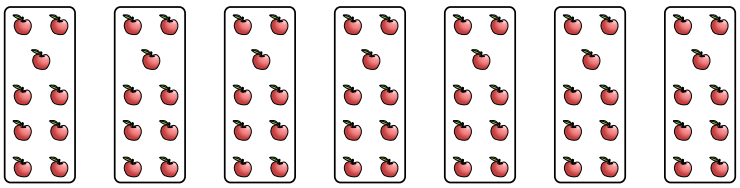

1) 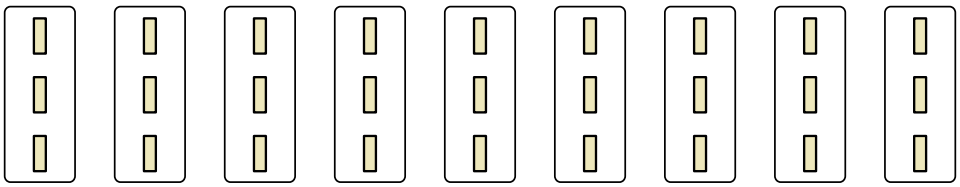

2) 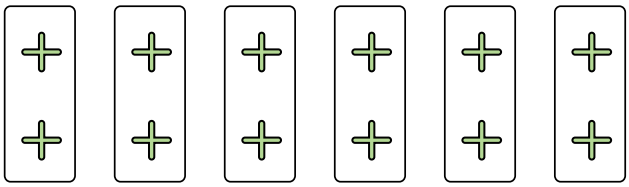

3) 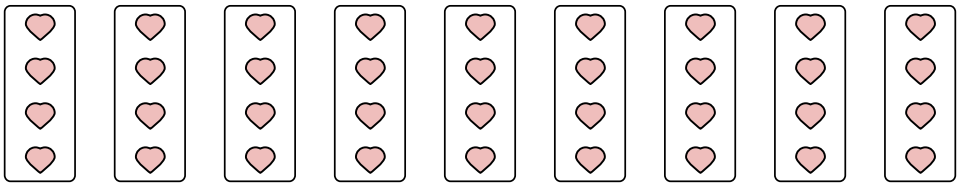

4) 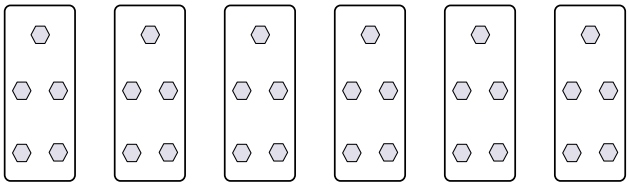

5) 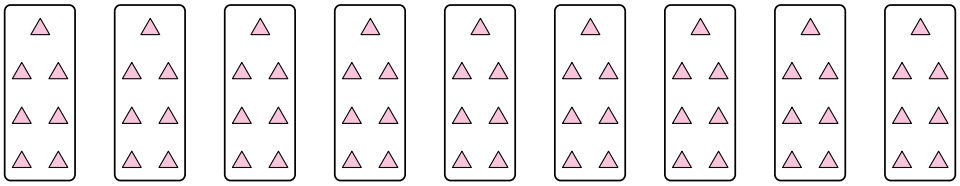

6) 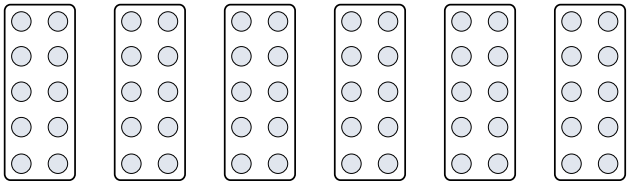

7) 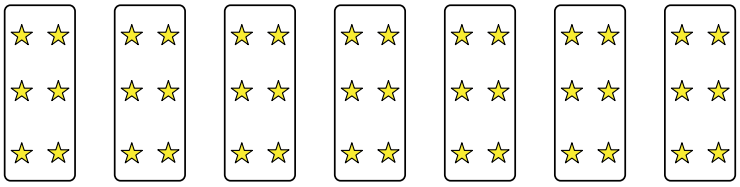

8) 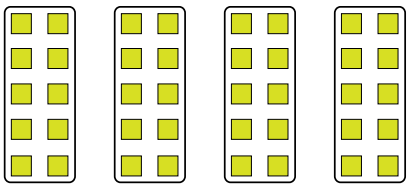

## Answers

Ex. 7×9=63

1. _____

2. _____

3. _____

4. _____

5. _____

6. _____

7. _____

8. _____



| 1-8 | 88 | 75 | 63 | 50 | 38 | 25 | 13 | 0 |
|---|---|---|---|---|---|---|---|---|

Rewriting Multiplication Problems

Name: **Answer Key**

**Express each set as a multiplication problem.**

**Ex)**

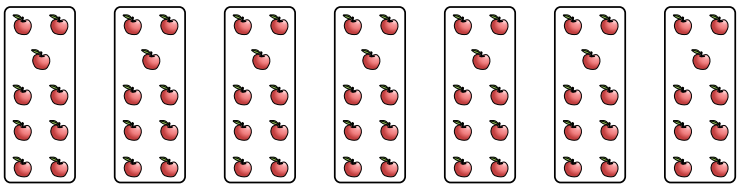

**1)**

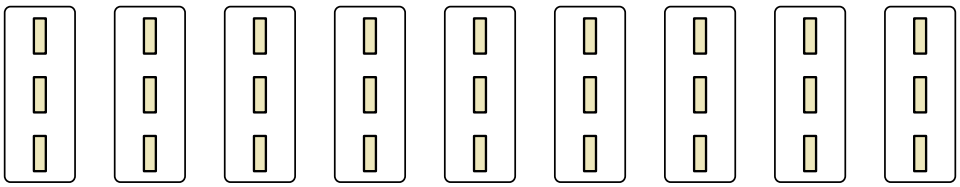

**2)**

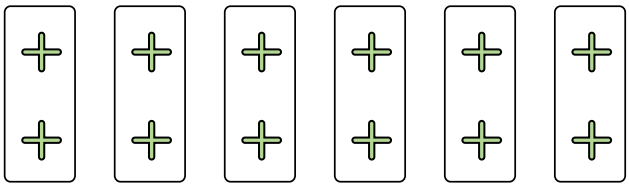

**3)**

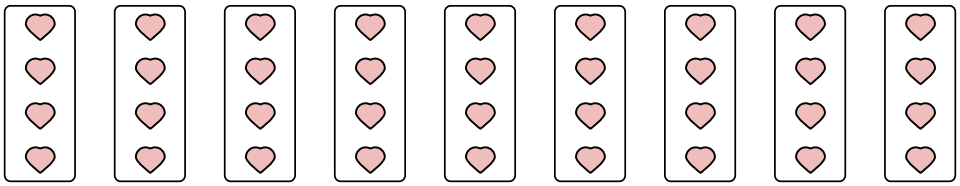

**4)**

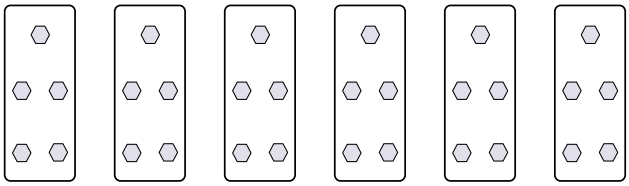

**5)**

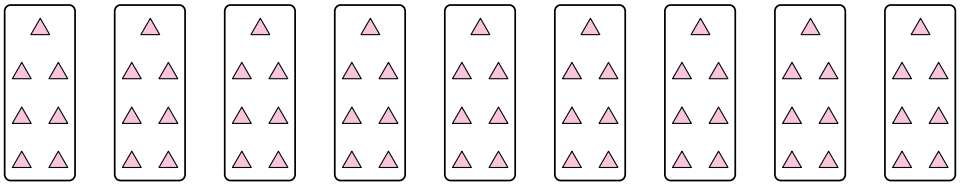

**6)**

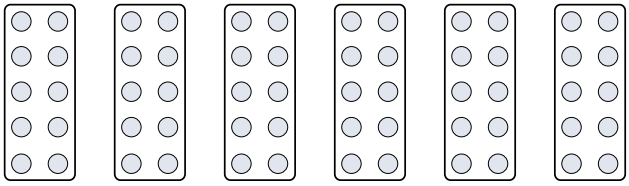

**7)**

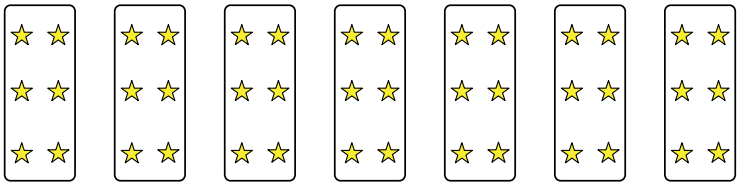

**8)**

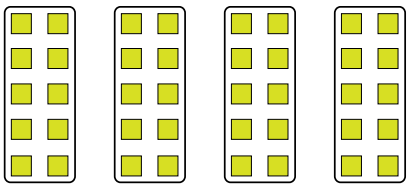

## Answers

Ex. 7×9=63

1. 9×3=27
2. 6×2=12
3. 9×4=36
4. 6×5=30
5. 9×7=63
6. 6×10=60
7. 7×6=42
8. 4×10=40



| 1-8 | 88 | 75 | 63 | 50 | 38 | 25 | 13 | 0 |
|---|---|---|---|---|---|---|---|---|