Estimating Distance (American) Name:

Determine which letter best represents the length / height.

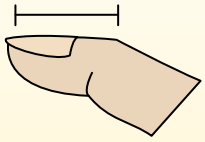

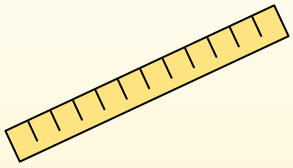

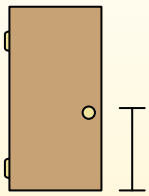

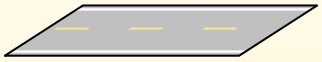

Inch (in)	Foot (ft)	Yard (yd)	Mile (mi)
An inch is about the distance of the last joint of your finger.	A foot is 12 inches. The length of a ruler.	1 yard is the same as 3 feet. From the floor to a door knob is about 1 yard.	A mile is 5,280 feet. Most major roads are at least a mile long.

1)

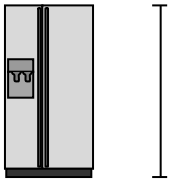

Refrigerator
A. 4 yards
B. 6 feet
C. 12 inches
D. 1 foot

2)

Battery
A. 2 feet
B. 2 inches
C. 2 yards
D. 2 miles

3)

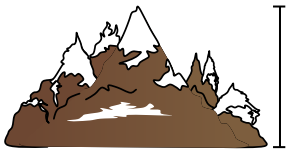

Mountain
A. 2 miles
B. 10 yards
C. 20 feet
D. 300 inches

4)

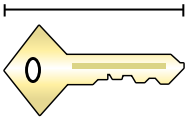

Key
A. 2 inches
B. 2 yards
C. 6 inches
D. 5 feet

5)

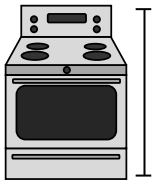

Stove
A. 4 feet
B. 3 miles
C. 4 inches
D. 2 feet

6)

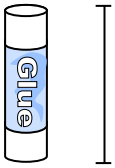

Glue Stick
A. 1 foot
B. 3 inches
C. 10 inches
D. 4 miles

7)

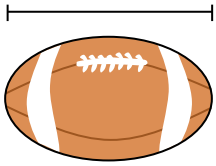

Football
A. 1 inch
B. 1 yard
C. 11 inches
D. 2 feet

8)

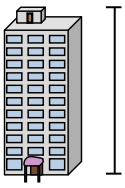

11 Story Building
A. 11 yards
B. 100 feet
C. 2 miles
D. 11 feet

9)

Dog
A. 2 feet
B. 2 yards
C. 4 inches
D. 4 yards

Answers

1. _____
2. _____
3. _____
4. _____
5. _____
6. _____
7. _____
8. _____
9. _____

Estimating Distance (American) Name: **Answer Key**

Determine which letter best represents the length / height.

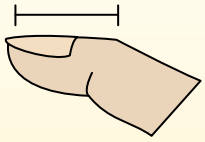

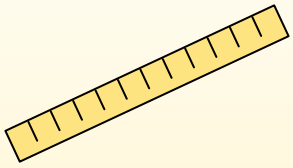

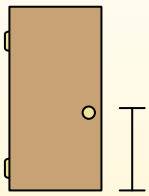

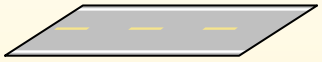

Inch (in)	Foot (ft)	Yard (yd)	Mile (mi)
An inch is about the distance of the last joint of your finger.	A foot is 12 inches. The length of a ruler.	1 yard is the same as 3 feet. From the floor to a door knob is about 1 yard.	A mile is 5,280 feet. Most major roads are at least a mile long.

1)

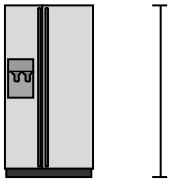

Refrigerator
A. 4 yards
B. 6 feet
C. 12 inches
D. 1 foot

2)

Battery
A. 2 feet
B. 2 inches
C. 2 yards
D. 2 miles

3)

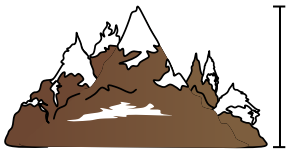

Mountain
A. 2 miles
B. 10 yards
C. 20 feet
D. 300 inches

4)

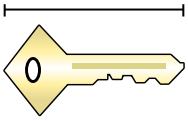

Key
A. 2 inches
B. 2 yards
C. 6 inches
D. 5 feet

5)

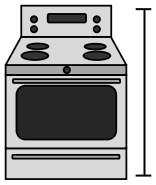

Stove
A. 4 feet
B. 3 miles
C. 4 inches
D. 2 feet

6)

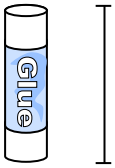

Glue Stick
A. 1 foot
B. 3 inches
C. 10 inches
D. 4 miles

7)

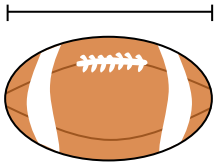

Football
A. 1 inch
B. 1 yard
C. 11 inches
D. 2 feet

8)

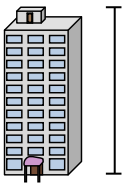

11 Story Building
A. 11 yards
B. 100 feet
C. 2 miles
D. 11 feet

9)

Dog
A. 2 feet
B. 2 yards
C. 4 inches
D. 4 yards

Answers

1. B
2. B
3. A
4. A
5. A
6. B
7. C
8. B
9. A

1-9	89	78	67	56	44	33	22	11	0