Reading Positive & Negative Coordinates Name:

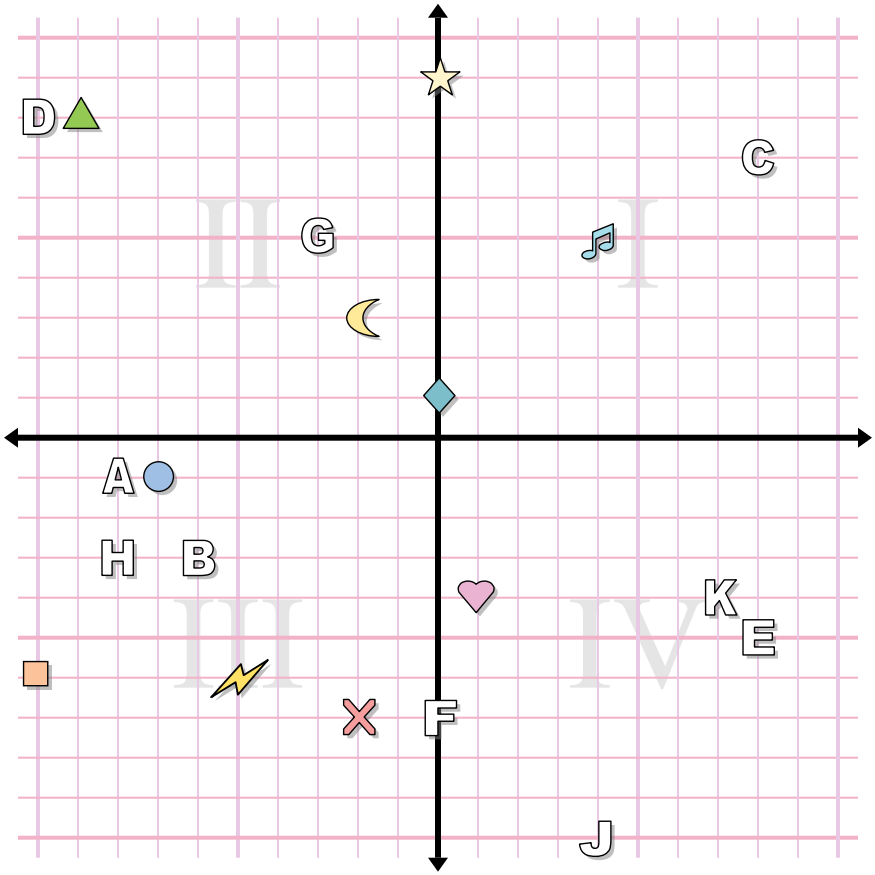

Determine the coordinates of each figure.

1) moon

2) music note

3) triangle

4) square

5) circle

6) cross

7) heart

8) diamond

9) star

10) lightning

Determine which letter is at each coordinate.

11) (-6 , -3)

12) (-10 , 8)

13) (8 , -5)

14) (4 , -10)

15) (-3 , 5)

16) (-8 , -3)

17) (0 , -7)

18) (7 , -4)

19) (-8 , -1)

20) (8 , 7)

Answers

1. _____
2. _____
3. _____
4. _____
5. _____
6. _____
7. _____
8. _____
9. _____
10. _____
11. _____
12. _____
13. _____
14. _____
15. _____
16. _____
17. _____
18. _____
19. _____
20. _____

1-10	95	90	85	80	75	70	65	60	55	50
11-20	45	40	35	30	25	20	15	10	5	0

Reading Positive & Negative Coordinates

Name: **Answer Key**

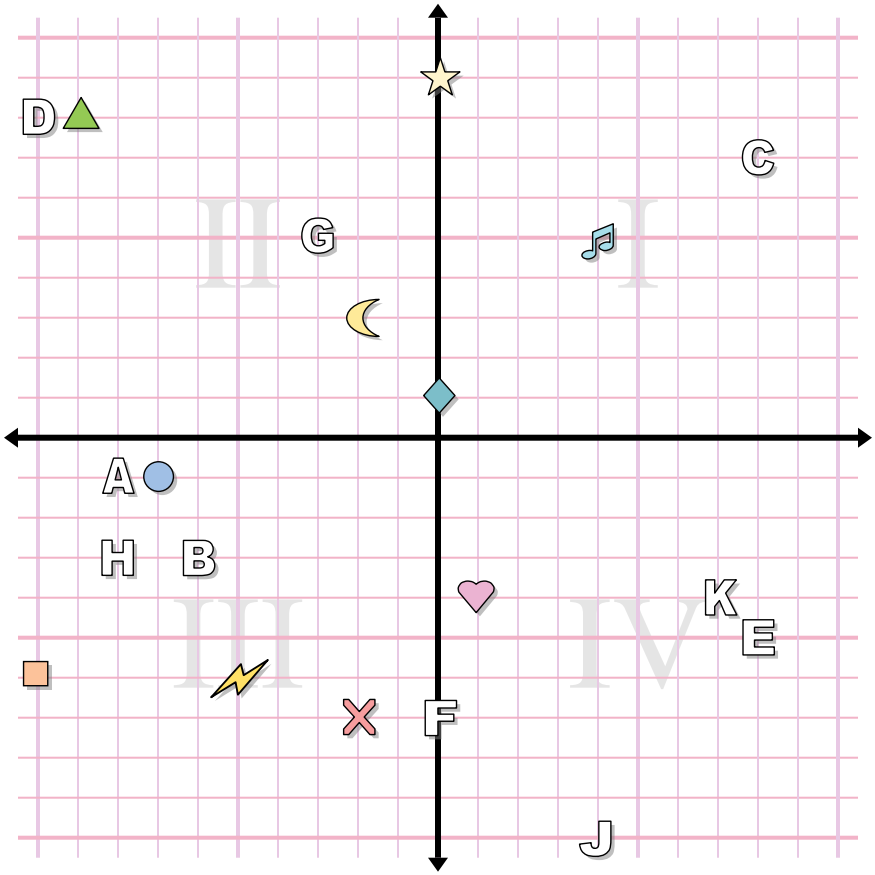

Determine the coordinates of each figure.

1) moon

2) music note

3) triangle

4) square

5) circle

6) cross

7) heart

8) diamond

9) star

10) lightning

Determine which letter is at each coordinate.

11) (-6 , -3)

12) (-10 , 8)

13) (8 , -5)

14) (4 , -10)

15) (-3 , 5)

16) (-8 , -3)

17) (0 , -7)

18) (7 , -4)

19) (-8 , -1)

20) (8 , 7)

Answers

1. (-2 , 3)
2. (4 , 5)
3. (-9 , 8)
4. (-10 , -6)
5. (-7 , -1)
6. (-2 , -7)
7. (1 , -4)
8. (0 , 1)
9. (0 , 9)
10. (-5 , -6)
11. B
12. D
13. E
14. J
15. G
16. H
17. F
18. K
19. A
20. C

1-10	95	90	85	80	75	70	65	60	55	50
11-20	45	40	35	30	25	20	15	10	5	0