Counting Shapes

Name:

Count the number of shapes shown.

1) 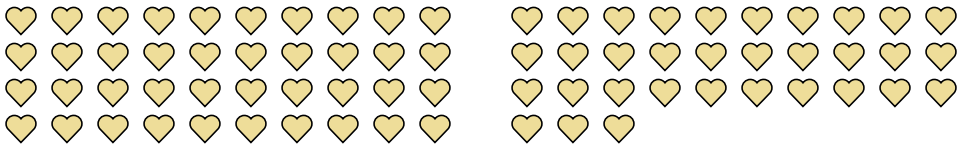

2) 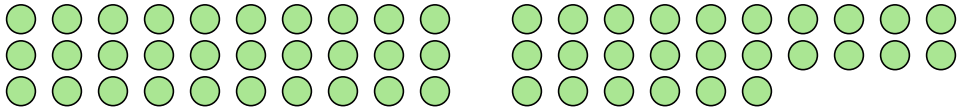

3) 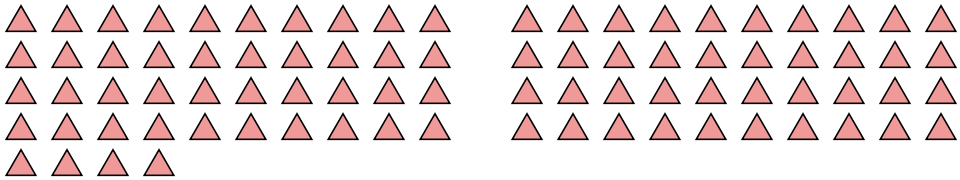

4) 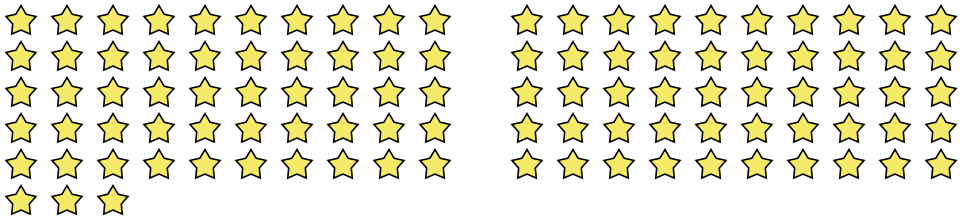

5) 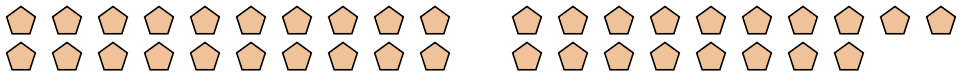

Answers

1. _____
2. _____
3. _____
4. _____
5. _____

1-5	80	60	40	20	0

Counting Shapes

Name: **Answer Key**

Count the number of shapes shown.

1) 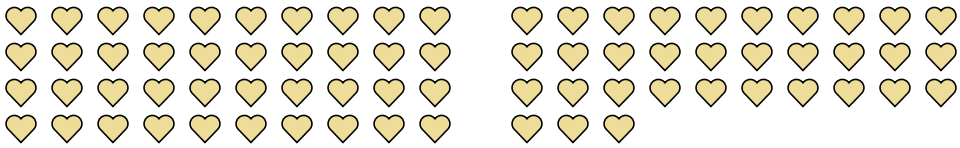

2) 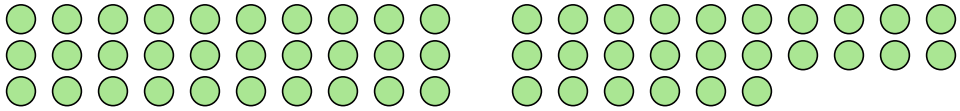

3) 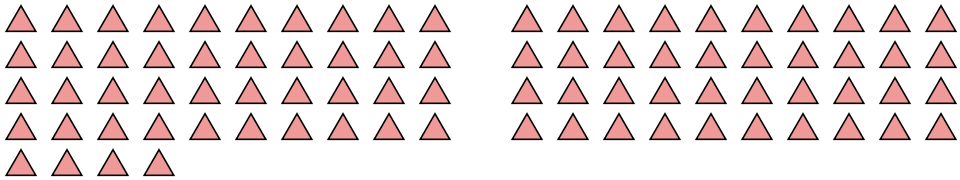

4) 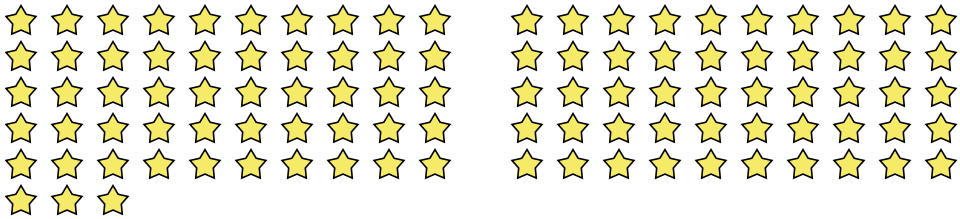

5) 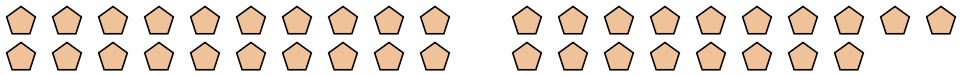

Answers

1. **73**
2. **56**
3. **84**
4. **103**
5. **38**

1-5	80	60	40	20	0