Reading a Bar Graph

Name:

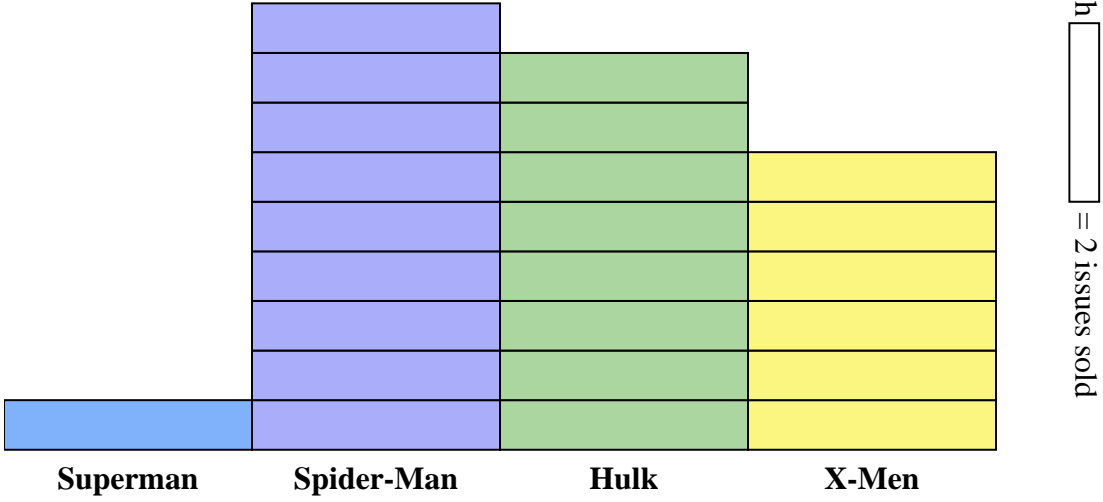

Solve each problem.

1) How many more issues of Spider-Man were sold than issues of Superman?

2) Which comic series sold the most issues?

3) Which comic series sold the fewest issues?

4) What is the total number of issues sold for all the comics?

5) Which sold fewer, issues of Hulk or issues of X-Men?

6) Which comic series sold more, Hulk or Spider-Man?

7) Which comic series sold exactly 16 issues?

8) How many issues of Superman were sold?

9) What is the combined number of Spider-Man and X-Men issues sold?

10) What is the difference in the number of X-Men issues sold and the number of Superman issues sold?

Answers

1. _____
2. _____
3. _____
4. _____
5. _____
6. _____
7. _____
8. _____
9. _____
10. _____

1-10	90	80	70	60	50	40	30	20	10	0

Reading a Bar Graph

Name: **Answer Key**

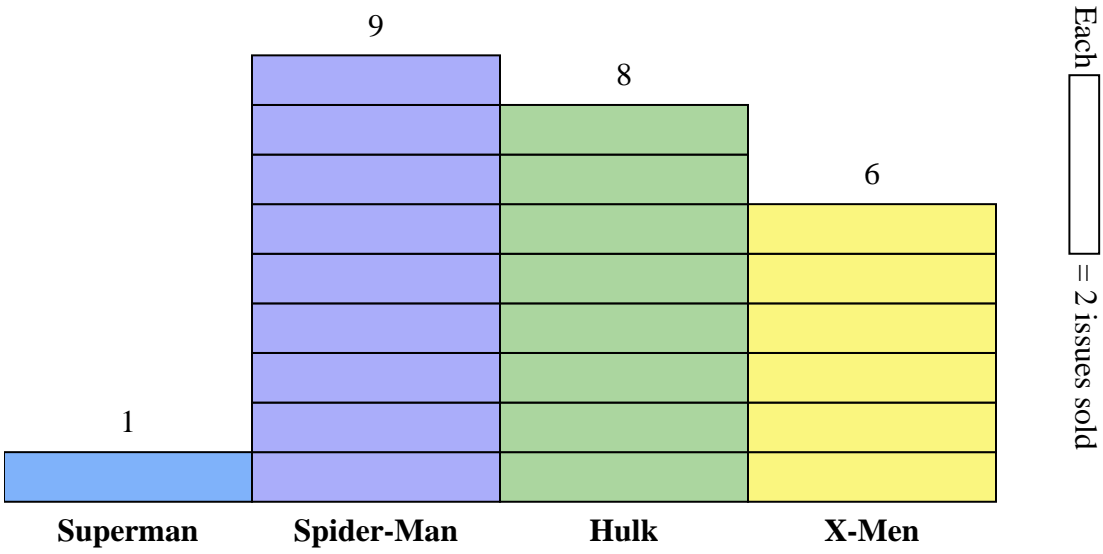

Solve each problem.

1) How many more issues of Spider-Man were sold than issues of Superman?

2) Which comic series sold the most issues?

3) Which comic series sold the fewest issues?

4) What is the total number of issues sold for all the comics?

5) Which sold fewer, issues of Hulk or issues of X-Men?

6) Which comic series sold more, Hulk or Spider-Man?

7) Which comic series sold exactly 16 issues?

8) How many issues of Superman were sold?

9) What is the combined number of Spider-Man and X-Men issues sold?

10) What is the difference in the number of X-Men issues sold and the number of Superman issues sold?

Answers

1. **16**
2. **Spider-Man**
3. **Superman**
4. **48**
5. **X-Men**
6. **Spider-Man**
7. **Hulk**
8. **2**
9. **30**
10. **10**

1-10	90	80	70	60	50	40	30	20	10	0