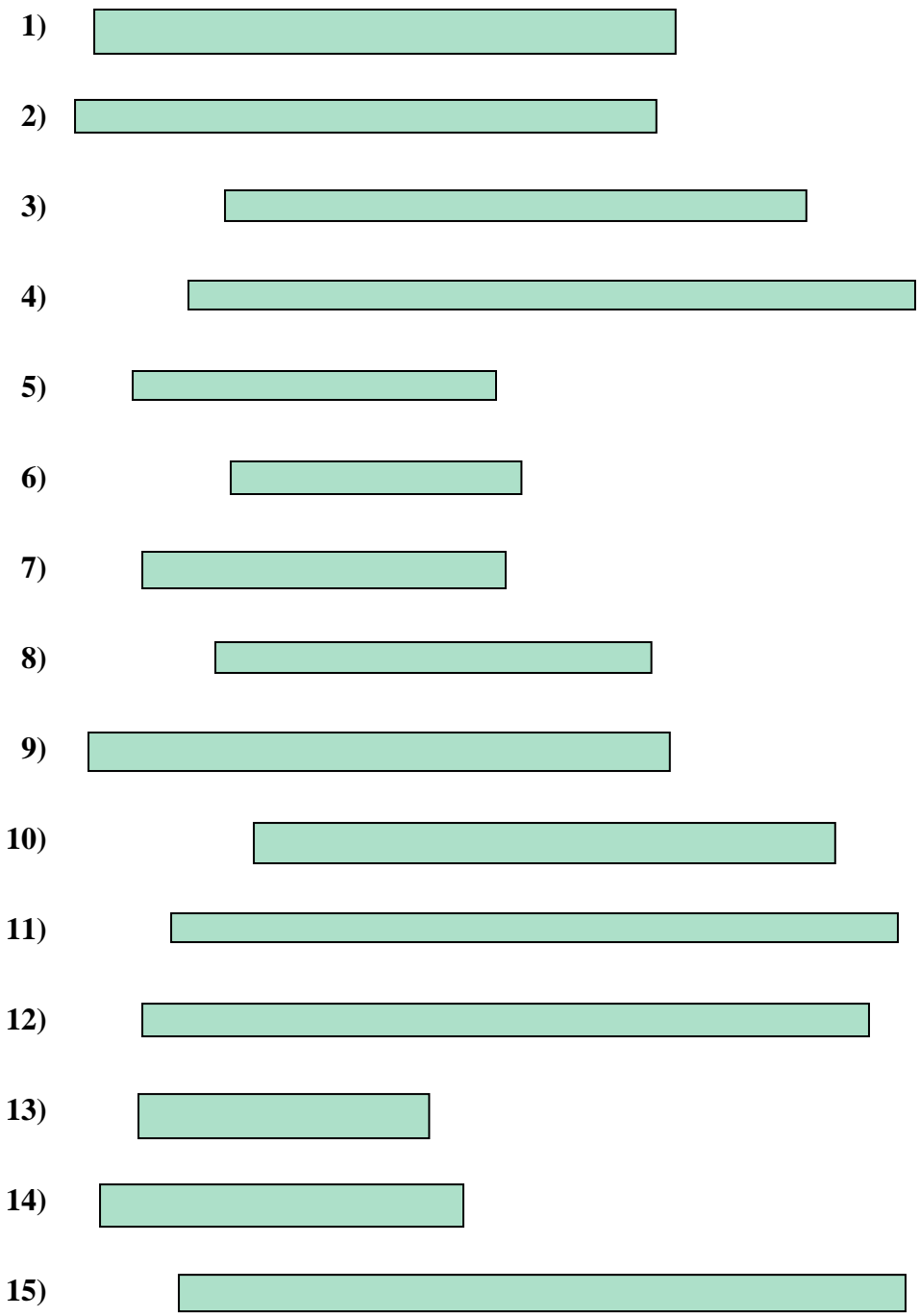

**Measure each of the bars (in centimeters) and then generate a line plot based on the information.**

## Line Plot

**Answers**

1. _____
2. _____
3. _____
4. _____
5. _____
6. _____
7. _____
8. _____
9. _____
10. _____
11. _____
12. _____
13. _____
14. _____
15. _____

| | | | | | | | | | | |
|---|---|---|---|---|---|---|---|---|---|---|
| 1-10 | 93 | 87 | 80 | 73 | 67 | 60 | 53 | 47 | 40 | 33 |
| 11-15 | 27 | 20 | 13 | 7 | 0 | | | | | |

Measuring and Plotting

Name: **Answer Key**

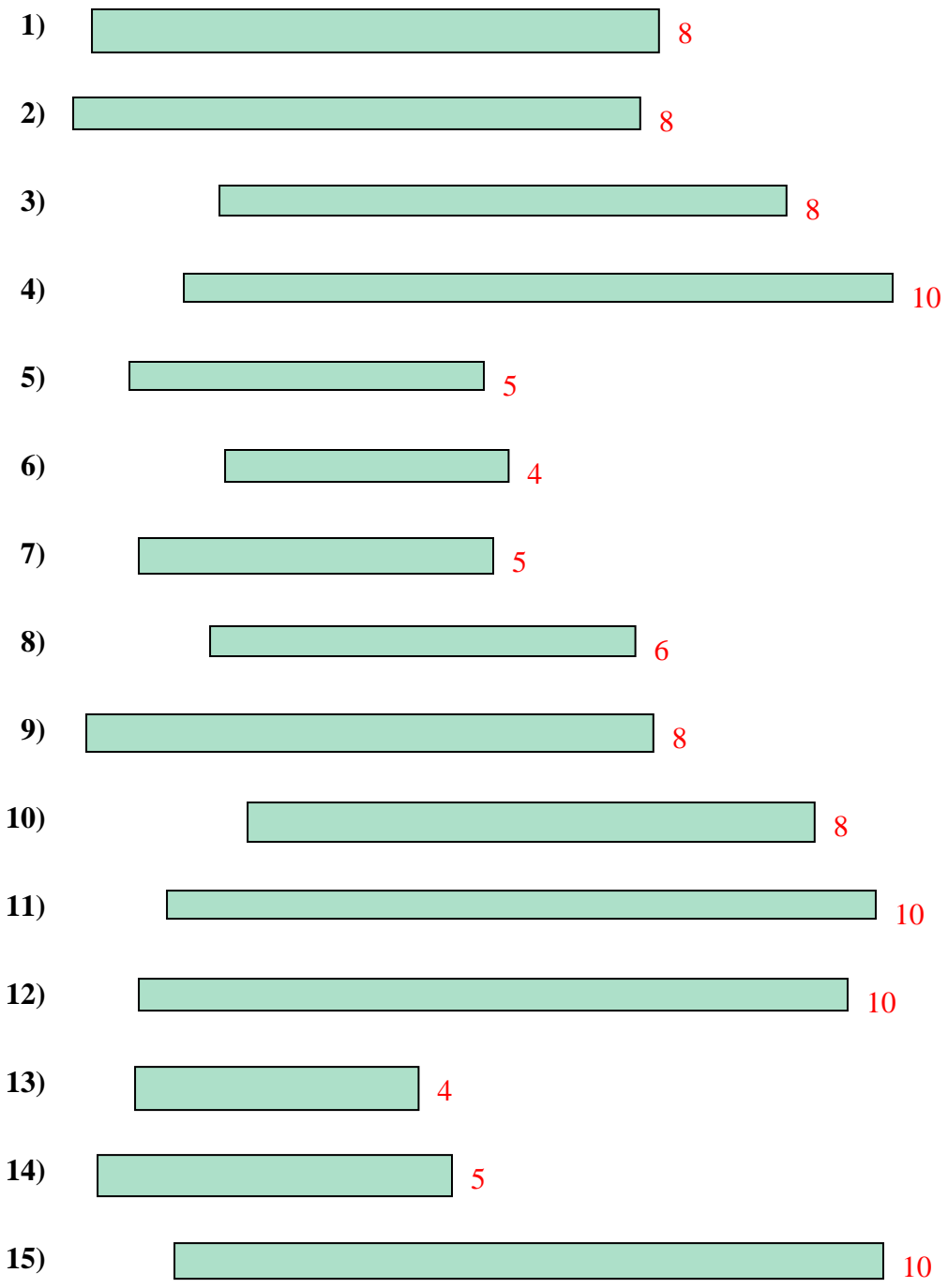

**Measure each of the bars (in centimeters) and then generate a line plot based on the information.**

## Line Plot

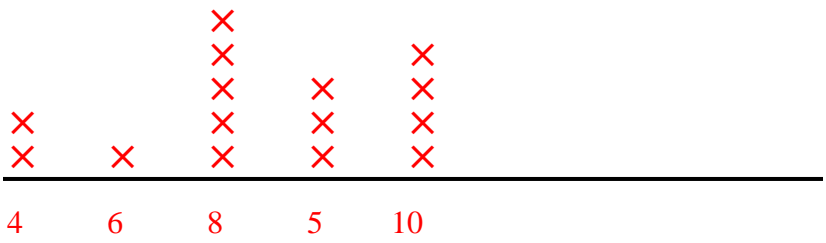


**Answers**

1. 8
2. 8
3. 8
4. 10
5. 5
6. 4
7. 5
8. 6
9. 8
10. 8
11. 10
12. 10
13. 4
14. 5
15. 10



| | | | | | | | | | | |
|---|---|---|---|---|---|---|---|---|---|---|
| 1-10 | 93 | 87 | 80 | 73 | 67 | 60 | 53 | 47 | 40 | 33 |
| 11-15 | 27 | 20 | 13 | 7 | 0 | | | | | |