Expressing Fractions Numerically

Name:

Write the shaded amount as a fraction.

1) 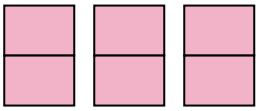

2) 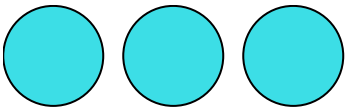

3) 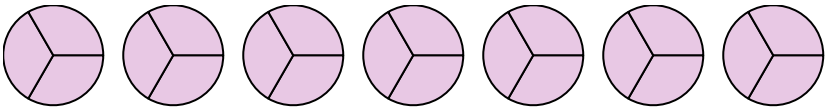

4) 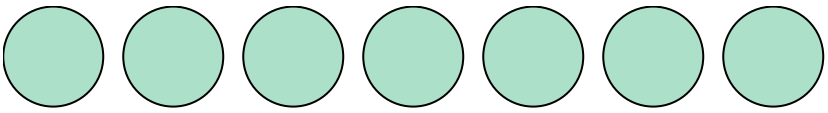

5) 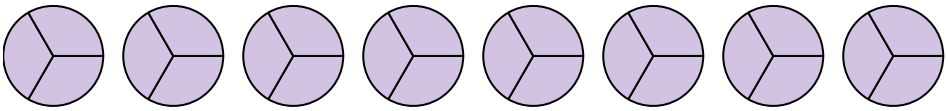

6) 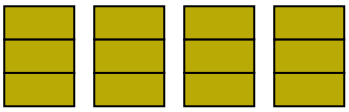

7) 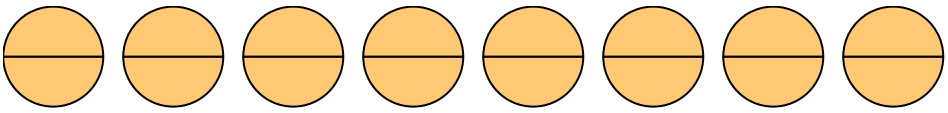

8) 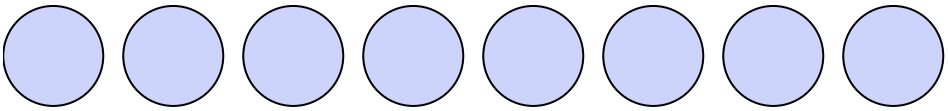

9) 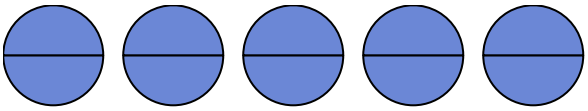

10) 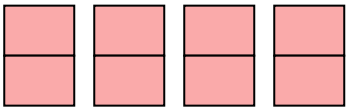

11) 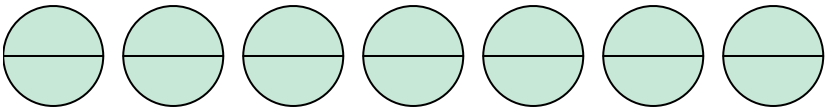

12) 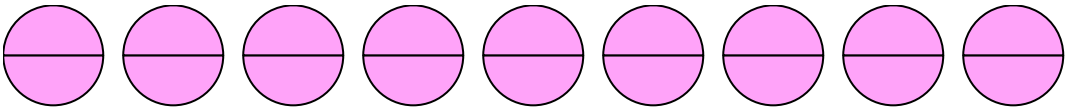

13) 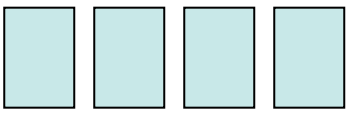

14) 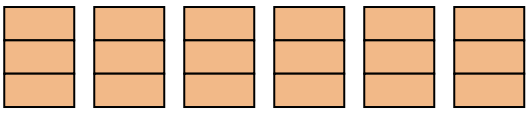

Answers

1. _____
2. _____
3. _____
4. _____
5. _____
6. _____
7. _____
8. _____
9. _____
10. _____
11. _____
12. _____
13. _____
14. _____

1-10	93	86	79	71	64	57	50	43	36	29
11-14	21	14	7	0						

Expressing Fractions Numerically

Name: **Answer Key**

Write the shaded amount as a fraction.

1) 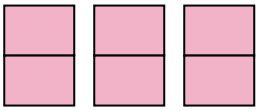

2) 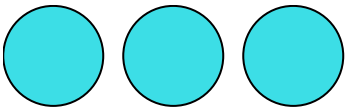

3) 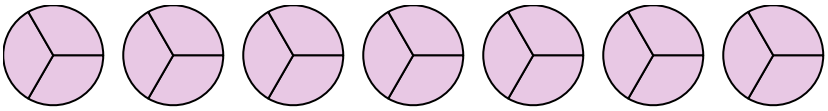

4) 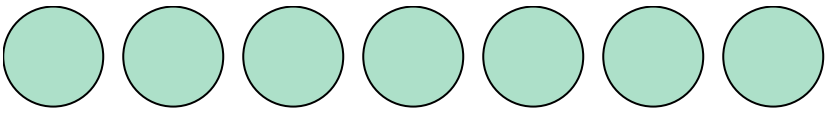

5) 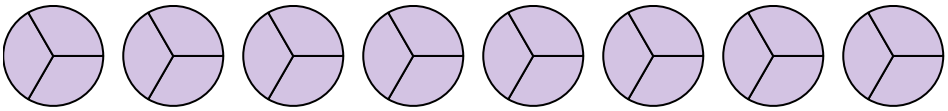

6) 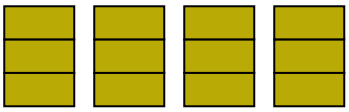

7) 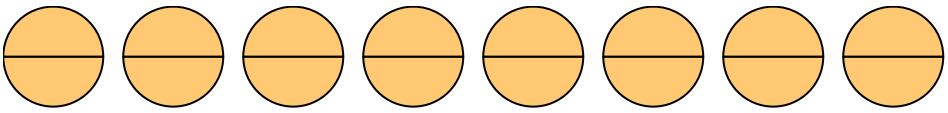

8) 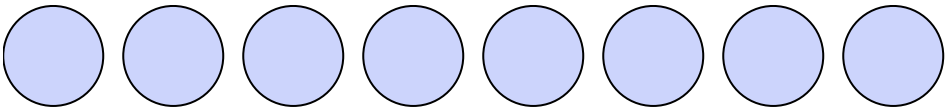

9) 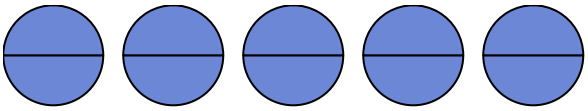

10) 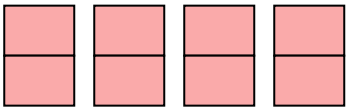

11) 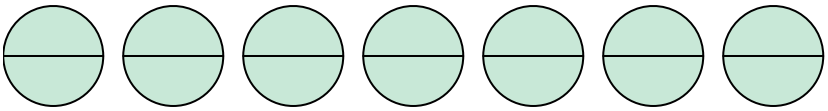

12) 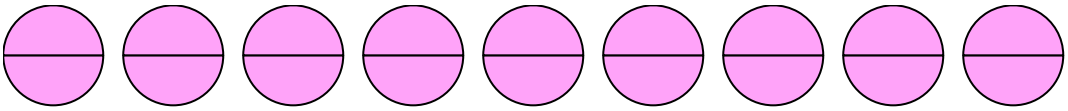

13) 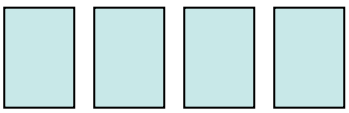

14) 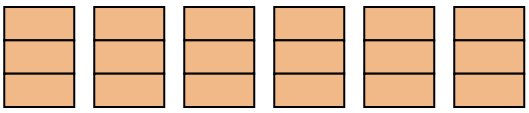

Answers

1. $^{6}/_{2}$
2. $^{3}/_{1}$
3. $^{21}/_{3}$
4. $^{7}/_{1}$
5. $^{24}/_{3}$
6. $^{12}/_{3}$
7. $^{16}/_{2}$
8. $^{8}/_{1}$
9. $^{10}/_{2}$
10. $^{8}/_{2}$
11. $^{14}/_{2}$
12. $^{18}/_{2}$
13. $^{4}/_{1}$
14. $^{18}/_{3}$

1-10	93	86	79	71	64	57	50	43	36	29
11-14	21	14	7	0						