Counting Objects

Name:

Count the amount of each of the different objects.

1)

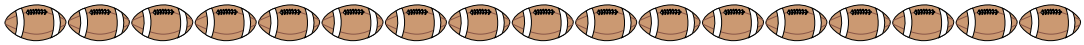

2)

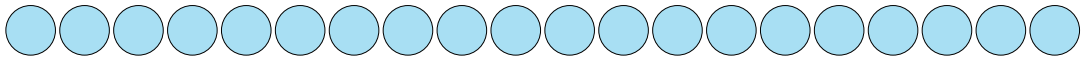

3)

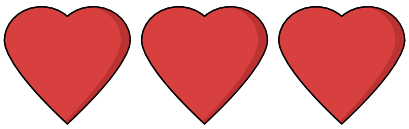

4)

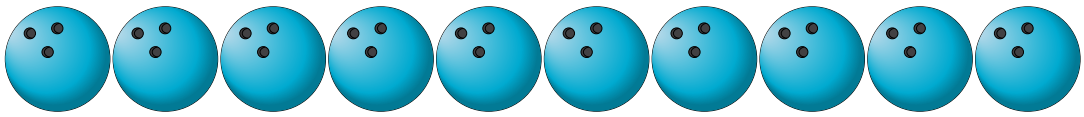

5)

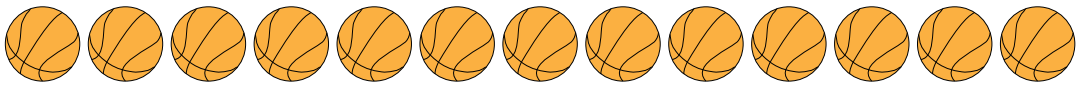

6)

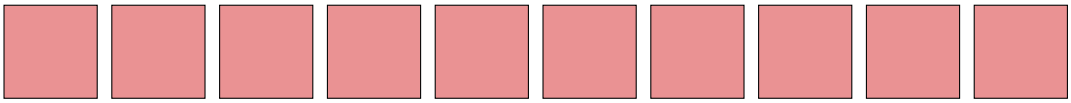

7)

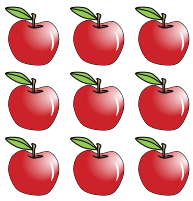

8)

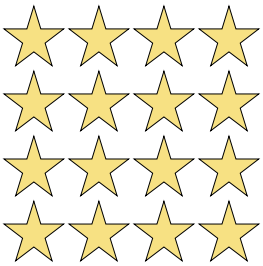

9)

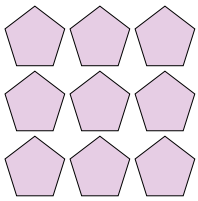

Answers

1. _____
2. _____
3. _____
4. _____
5. _____
6. _____
7. _____
8. _____
9. _____

1-9	89	78	67	56	44	33	22	11	0

Counting Objects

Name: **Answer Key**

Count the amount of each of the different objects.

1) 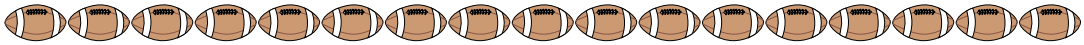

2) 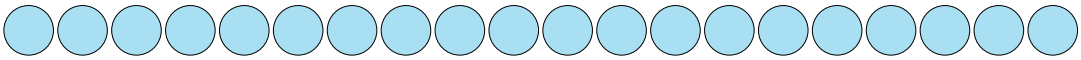

3) 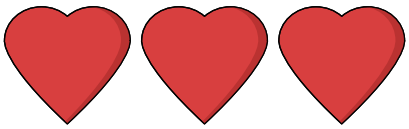

4) 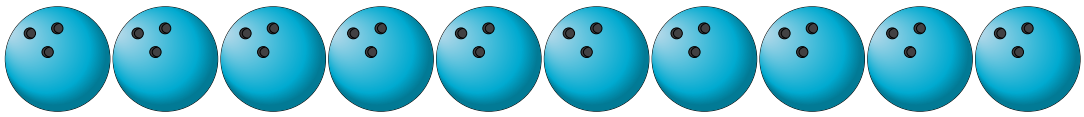

5) 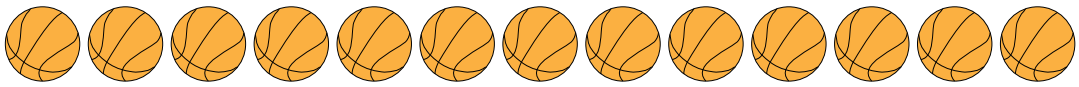

6) 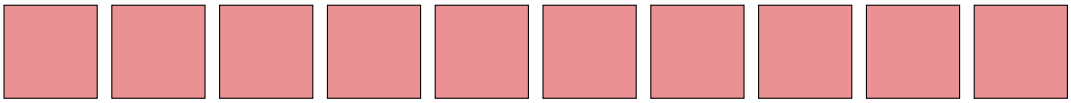

7) 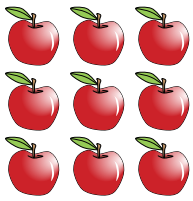

8) 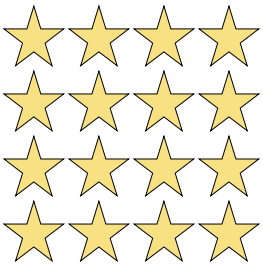

9) 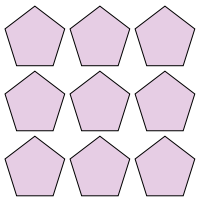

Answers

1. 17
2. 20
3. 3
4. 10
5. 13
6. 10
7. 9
8. 16
9. 9

1-9	89	78	67	56	44	33	22	11	0