Identifying Irregular Shapes

Name:

Identify the type of shape shown.

1)

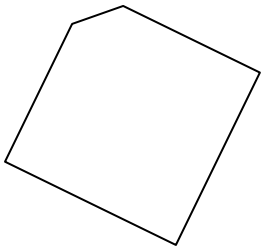

2)

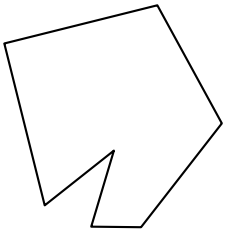

3)

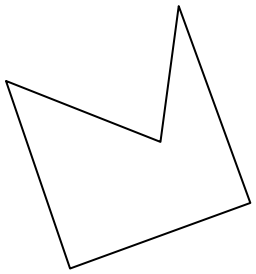

4)

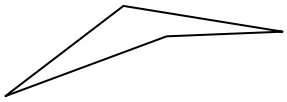

5)

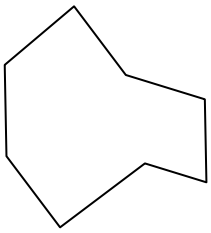

6)

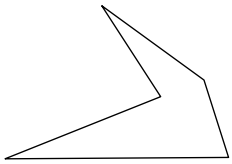

7)

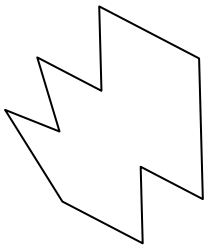

8)

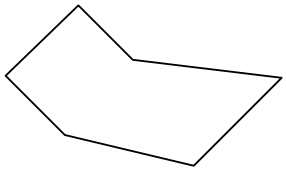

9)

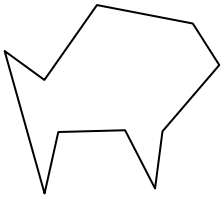

10)

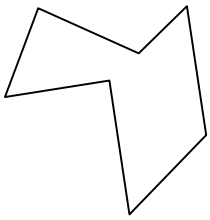

11)

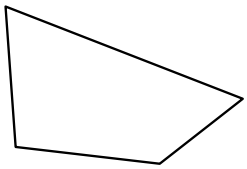

12)

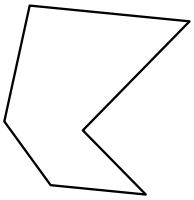

13)

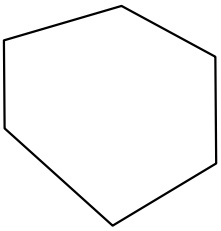

14)

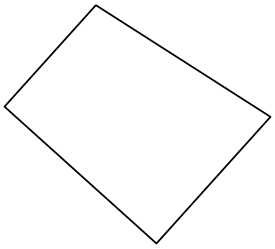

15)

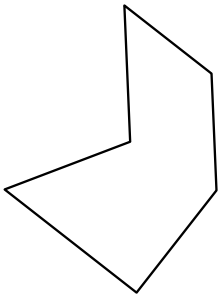

Answers

1. _____
2. _____
3. _____
4. _____
5. _____
6. _____
7. _____
8. _____
9. _____
10. _____
11. _____
12. _____
13. _____
14. _____
15. _____

1-10	93	87	80	73	67	60	53	47	40	33
11-15	27	20	13	7	0					

Identifying Irregular Shapes

Name: **Answer Key**

Identify the type of shape shown.

1)

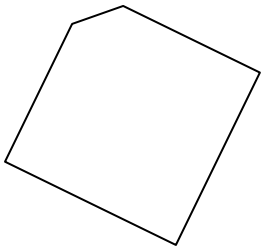

2)

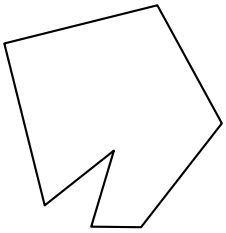

3)

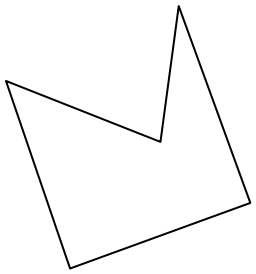

4)

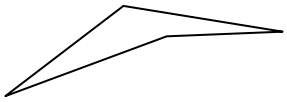

5)

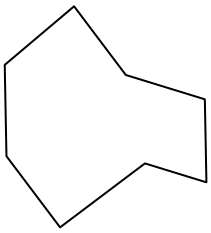

6)

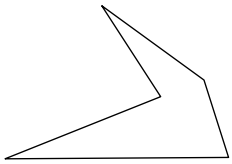

7)

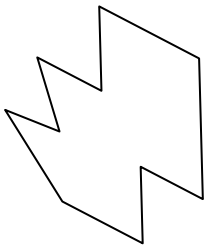

8)

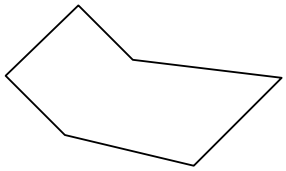

9)

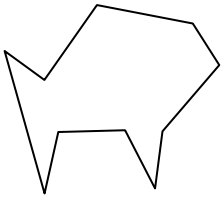

10)

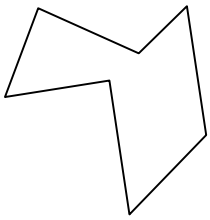

11)

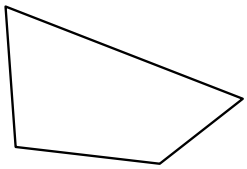

12)

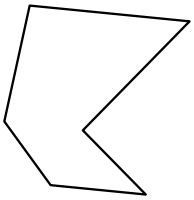

13)

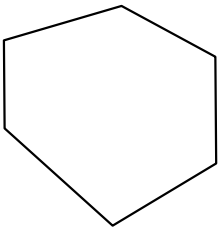

14)

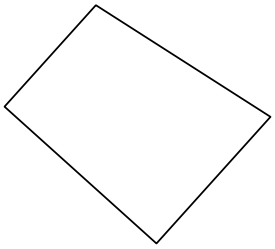

15)

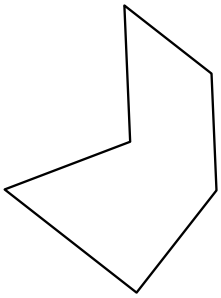

Answers

1. pentagon
2. heptagon
3. pentagon
4. quadrilateral
5. octagon
6. pentagon
7. decagon
8. hexagon
9. decagon
10. heptagon
11. quadrilateral
12. hexagon
13. hexagon
14. quadrilateral
15. hexagon

1-10	93	87	80	73	67	60	53	47	40	33
11-15	27	20	13	7	0					