Rewriting Multiplication Problems

Name:

Express each set as a multiplication problem.

Ex) 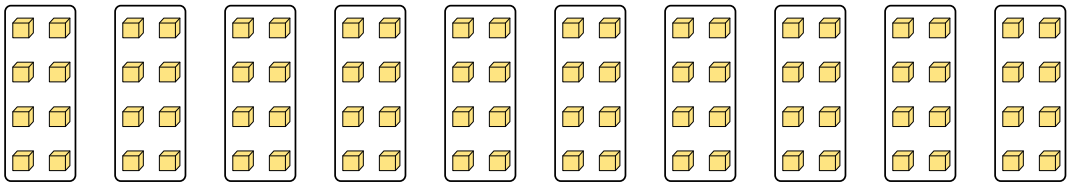

1) 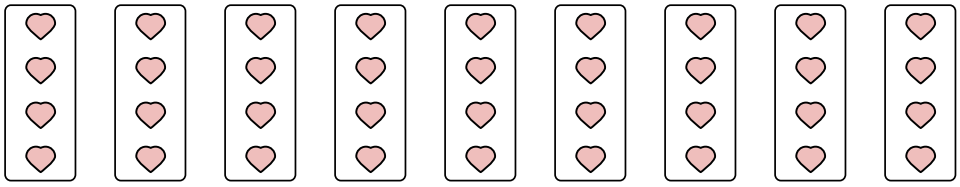

2) 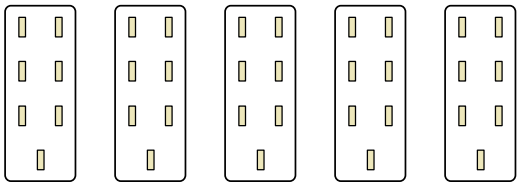

3) 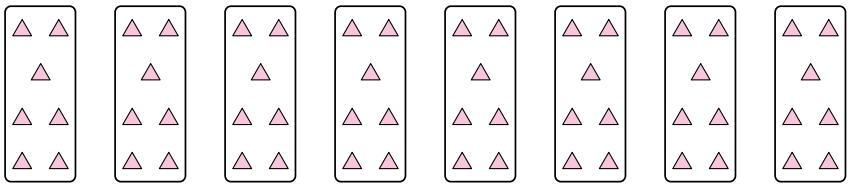

4) 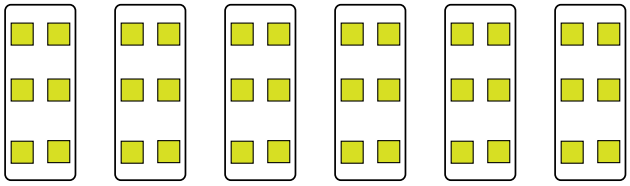

5) 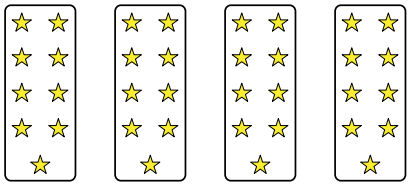

6) 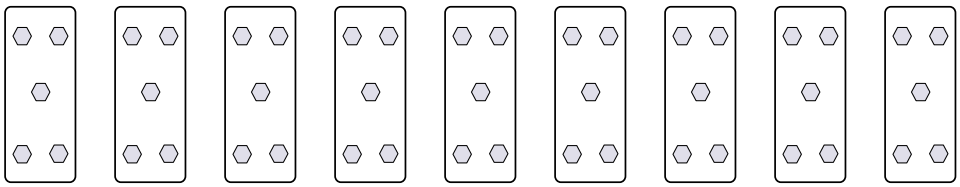

7) 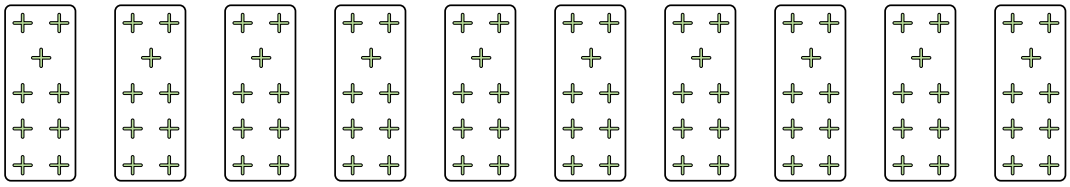

8) 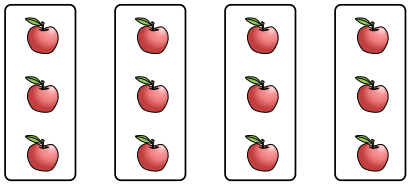

Answers

Ex. 10•8=80

1. _____

2. _____

3. _____

4. _____

5. _____

6. _____

7. _____

8. _____

1-8	88	75	63	50	38	25	13	0

Rewriting Multiplication Problems Name: **Answer Key**

Express each set as a multiplication problem.

Ex)

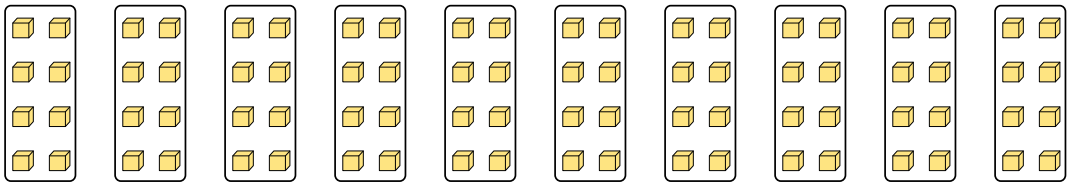

1)

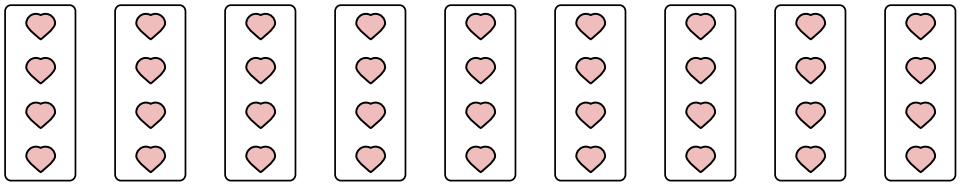

2)

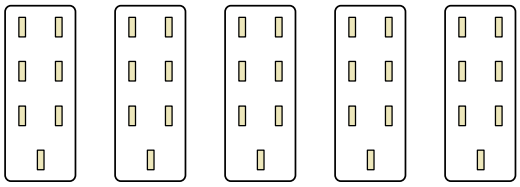

3)

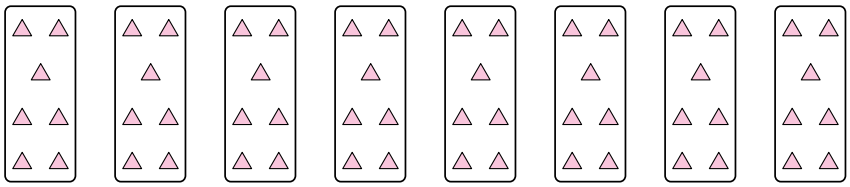

4)

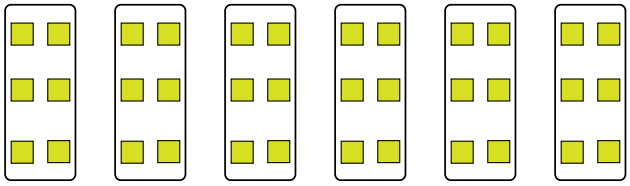

5)

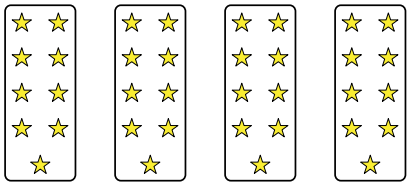

6)

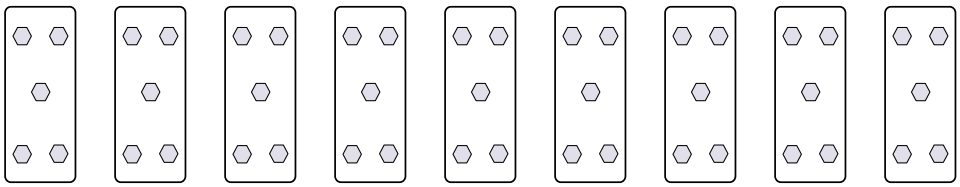

7)

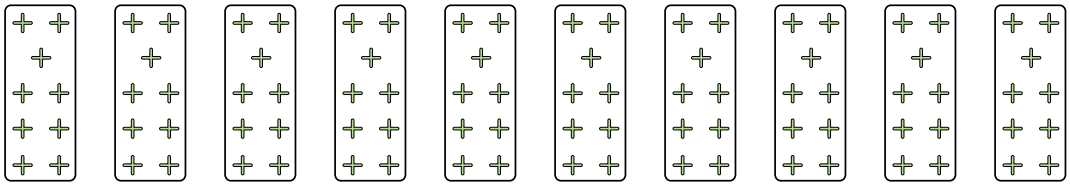

8)

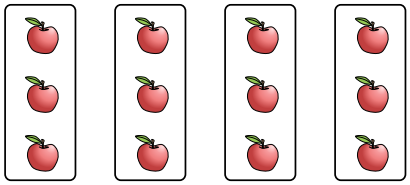

Answers

Ex. 10•8=80

1. 9•4=36
2. 5•7=35
3. 8•7=56
4. 6•6=36
5. 4•9=36
6. 9•5=45
7. 10•9=90
8. 4•3=12

1-8	88	75	63	50	38	25	13	0