Determining Decimal Value with Blocks

Name:

Use the block on the left to find the value of the set of blocks on the right.

1) 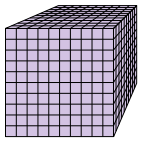 = 1

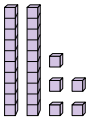

2) 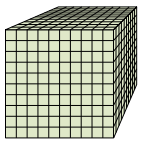 = 1

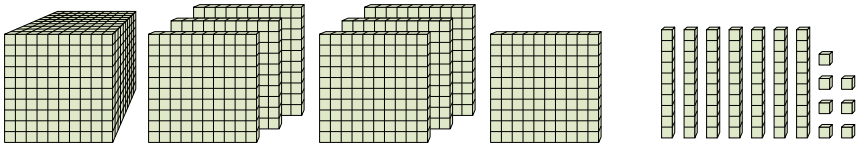

3) 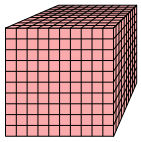 = 1

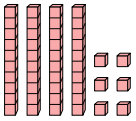

4) 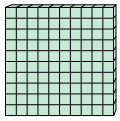 = 1

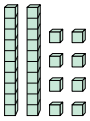

5) 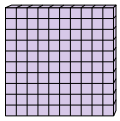 = 1

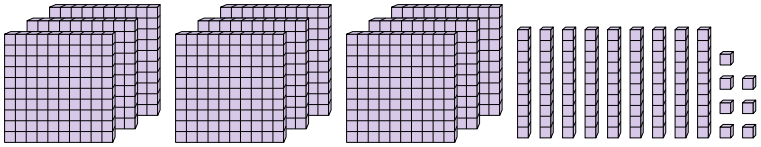

6) 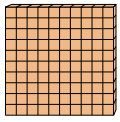 = 1

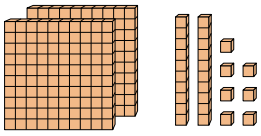

7) 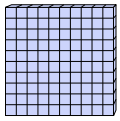 = 1

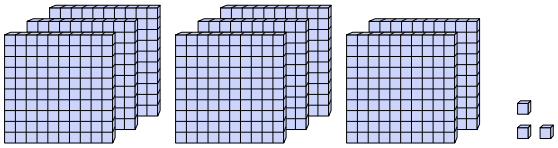

8) 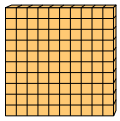 = 1

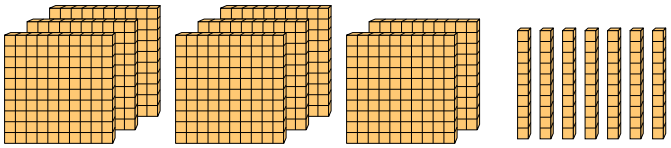

9) 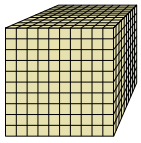 = 1

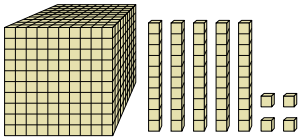

10) 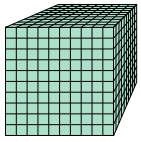 = 1

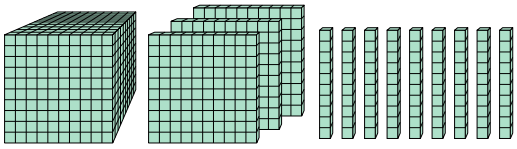

Answers

1. _____
2. _____
3. _____
4. _____
5. _____
6. _____
7. _____
8. _____
9. _____
10. _____

1-10	90	80	70	60	50	40	30	20	10	0

Determining Decimal Value with Blocks

Name: **Answer Key**

Use the block on the left to find the value of the set of blocks on the right.

1) 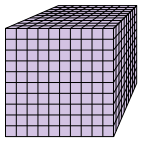 = 1

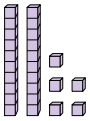

2) 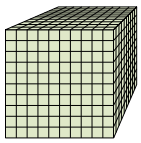 = 1

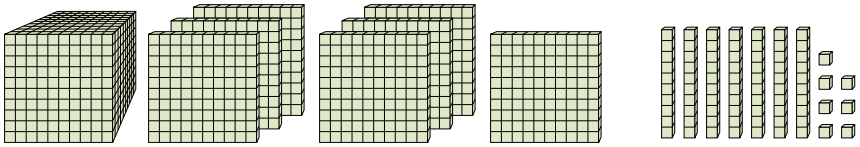

3) 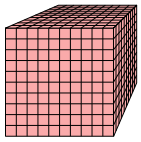 = 1

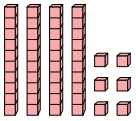

4) 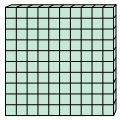 = 1

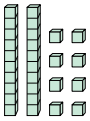

5) 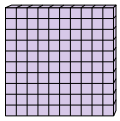 = 1

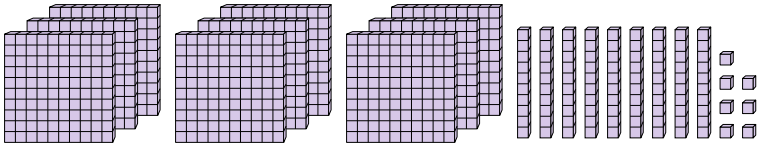

6) 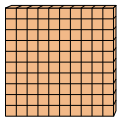 = 1

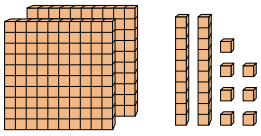

7) 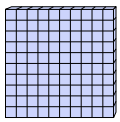 = 1

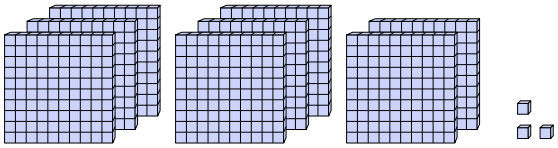

8) 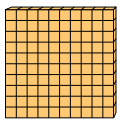 = 1

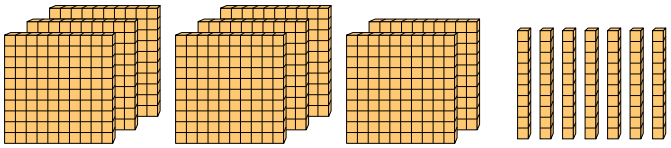

9) 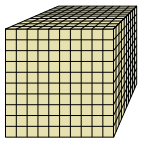 = 1

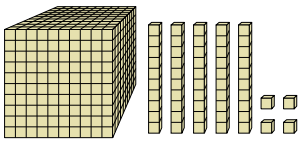

10) 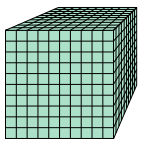 = 1

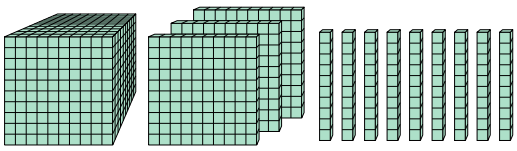

Answers

1. 0.025
2. 1.777
3. 0.046
4. 0.28
5. 9.97
6. 2.27
7. 8.03
8. 8.7
9. 1.054
10. 1.39

1-10	90	80	70	60	50	40	30	20	10	0