Matching Addition

Name:

Express the visual problem as an equation with answer.

1)

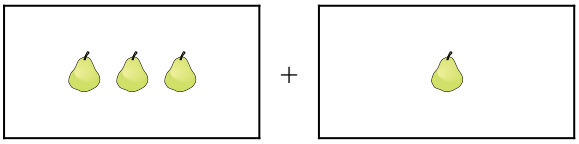

2)

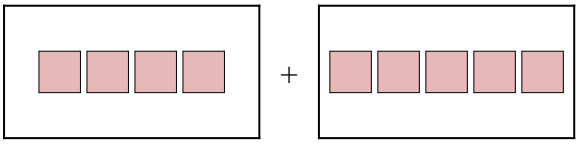

3)

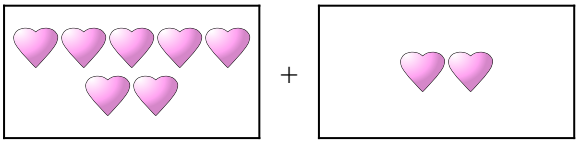

4)

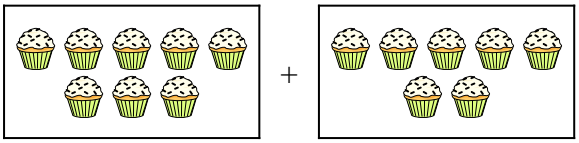

5)

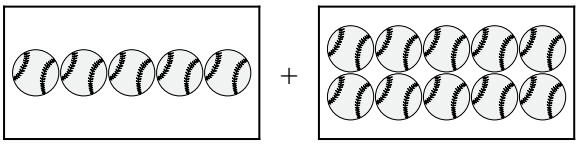

6)

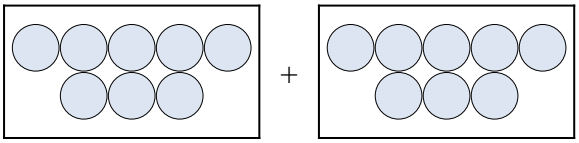

7)

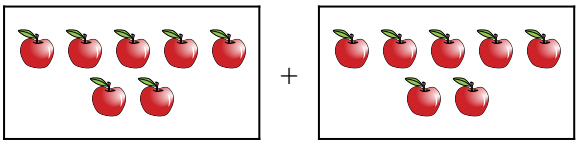

8)

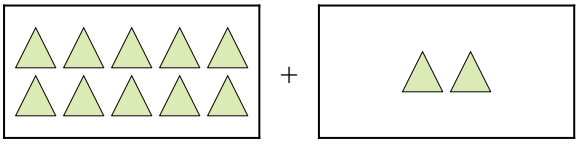

9)

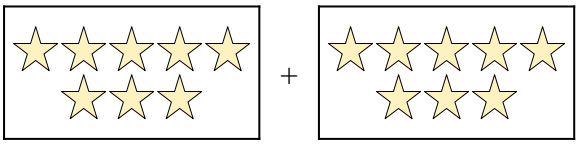

10)

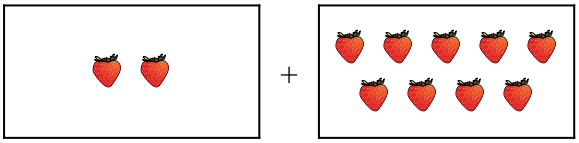

Answers

1. _____
2. _____
3. _____
4. _____
5. _____
6. _____
7. _____
8. _____
9. _____
10. _____

1-10	90	80	70	60	50	40	30	20	10	0

Matching Addition

Name: **Answer Key**

Express the visual problem as an equation with answer.

1) 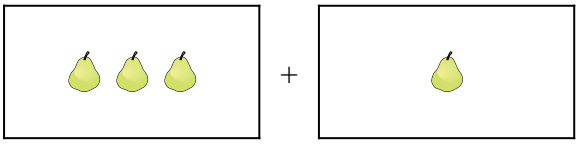

2) 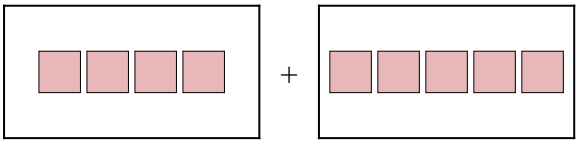

3) 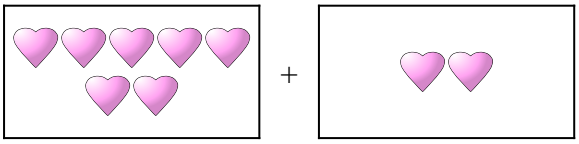

4) 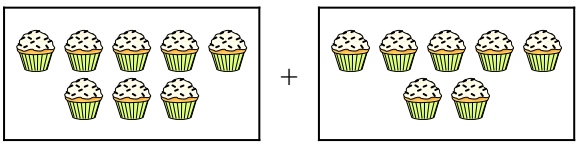

5) 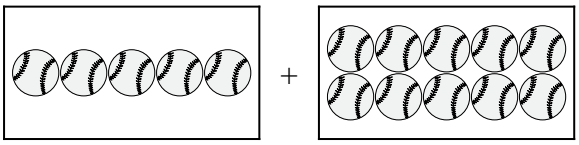

6) 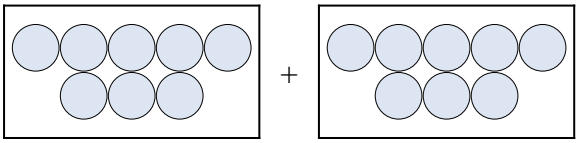

7) 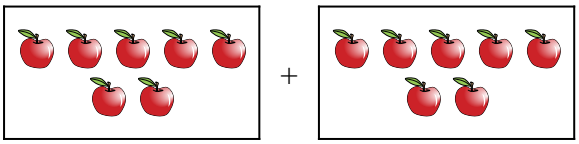

8) 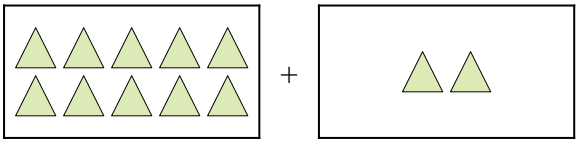

9) 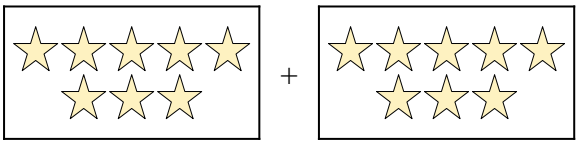

10) 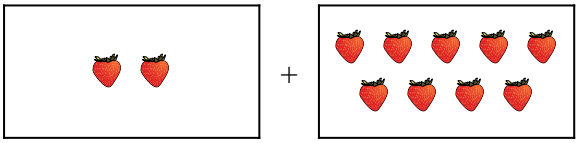

Answers

1. **3 + 1 = 4**
2. **4 + 5 = 9**
3. **7 + 2 = 9**
4. **8 + 7 = 15**
5. **5 + 10 = 15**
6. **8 + 8 = 16**
7. **7 + 7 = 14**
8. **10 + 2 = 12**
9. **8 + 8 = 16**
10. **2 + 9 = 11**

1-10	90	80	70	60	50	40	30	20	10	0