# Identifying Quantity with 100 blocks

Name:

**Use the blocks to determine the total quantities.**

**Ex)** 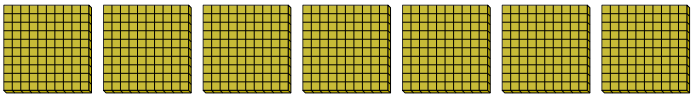

7 hundreds = 70 tens = 700 ones

**1)** 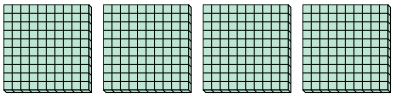

_____ hundreds = _____ tens = _____ ones

**2)** 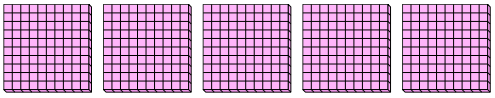

_____ hundreds = _____ tens = _____ ones

**3)** 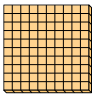

_____ hundreds = _____ tens = _____ ones

**4)** 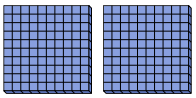

_____ hundreds = _____ tens = _____ ones

**5)** 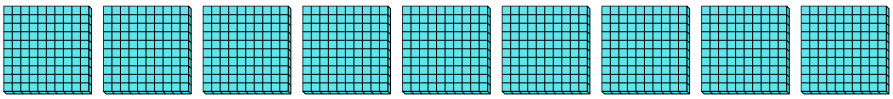

_____ hundreds = _____ tens = _____ ones

**6)** 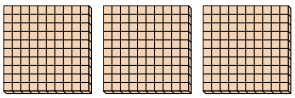

_____ hundreds = _____ tens = _____ ones

**7)** 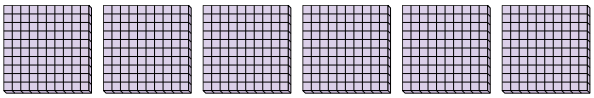

_____ hundreds = _____ tens = _____ ones

**8)** 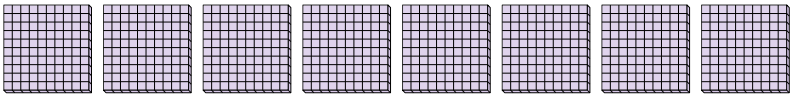

_____ hundreds = _____ tens = _____ ones

## Answers

| | | | |
|---|---|---|---|
| Ex. | 7 | 70 | 700 |
| 1. | | | |
| 2. | | | |
| 3. | | | |
| 4. | | | |
| 5. | | | |
| 6. | | | |
| 7. | | | |
| 8. | | | |



| 1-8 | 88 | 75 | 63 | 50 | 38 | 25 | 13 | 0 |
|---|---|---|---|---|---|---|---|---|

Identifying Quantity with 100 blocks

Name: **Answer Key**

**Use the blocks to determine the total quantities.**

**Ex)**

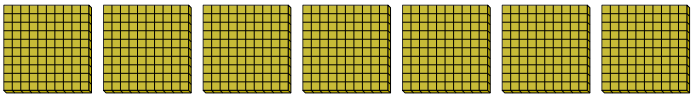

7 hundreds = 70 tens = 700 ones

**1)**

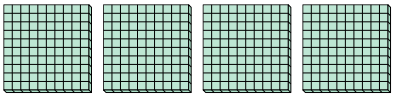

4 hundreds = 40 tens = 400 ones

**2)**

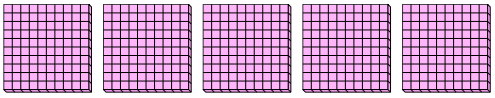

5 hundreds = 50 tens = 500 ones

**3)**

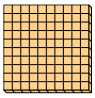

1 hundreds = 10 tens = 100 ones

**4)**

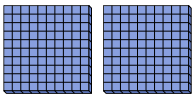

2 hundreds = 20 tens = 200 ones

**5)**

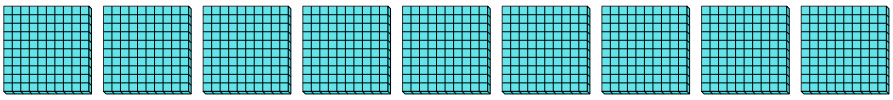

9 hundreds = 90 tens = 900 ones

**6)**

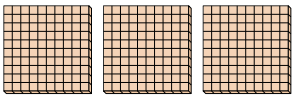

3 hundreds = 30 tens = 300 ones

**7)**

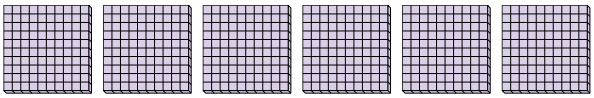

6 hundreds = 60 tens = 600 ones

**8)**

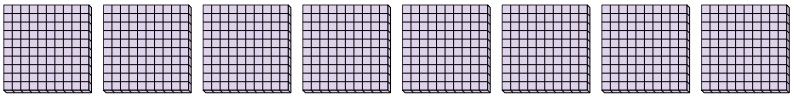

8 hundreds = 80 tens = 800 ones

## Answers

| | | | |
|---|---|---|---|
| Ex. | 7 | 70 | 700 |
| 1. | 4 | 40 | 400 |
| 2. | 5 | 50 | 500 |
| 3. | 1 | 10 | 100 |
| 4. | 2 | 20 | 200 |
| 5. | 9 | 90 | 900 |
| 6. | 3 | 30 | 300 |
| 7. | 6 | 60 | 600 |
| 8. | 8 | 80 | 800 |



| 1-8 | 88 | 75 | 63 | 50 | 38 | 25 | 13 | 0 |
|---|---|---|---|---|---|---|---|---|