Creating Clocks Name:

Draw the hour and minute hand on the clock so it represents the time shown.

1) 1:33

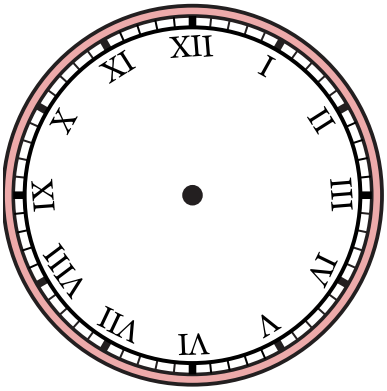

2)

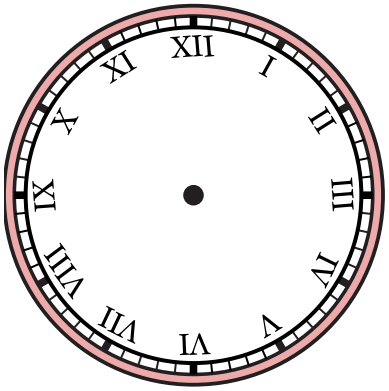

12:59

3) 5:23

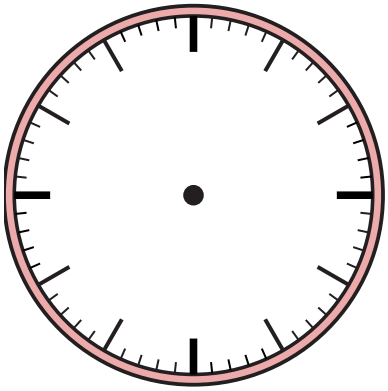

4)

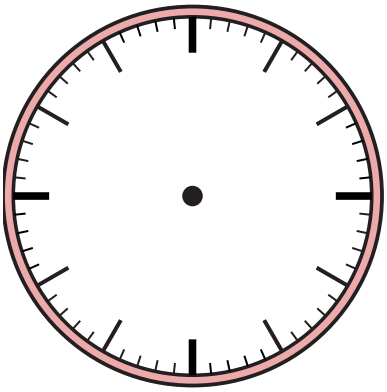

11:35

5) 4:09

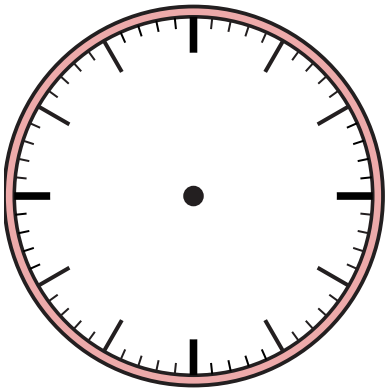

6) 9:59

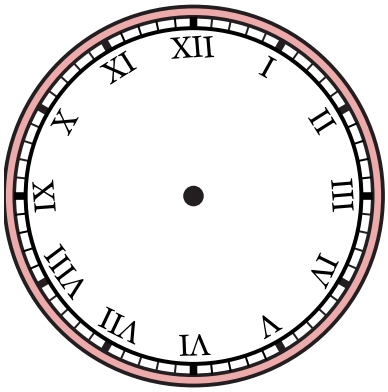

7) 4:10

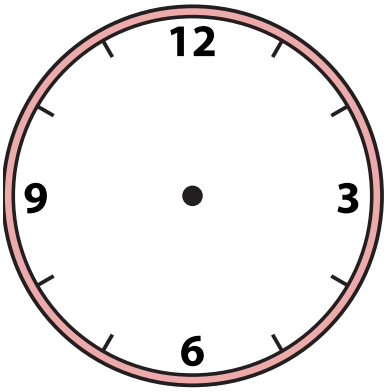

8)

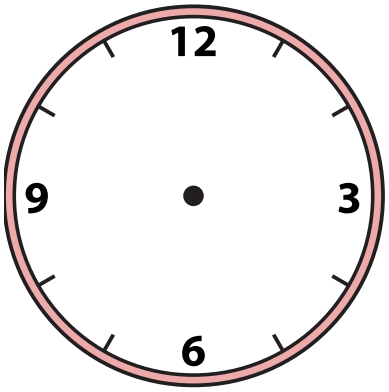

11:23

9) 4:44

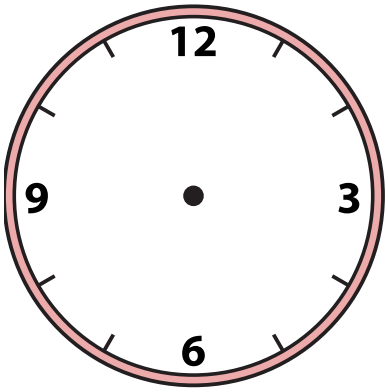

Creating Clocks Name: **Answer Key**

Draw the hour and minute hand on the clock so it represents the time shown.

1) 1:33

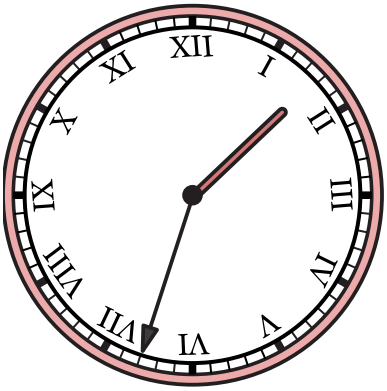

2)

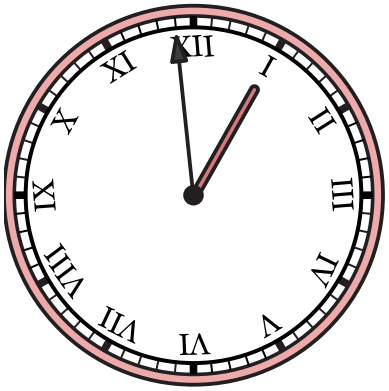

12:59

3) 5:23

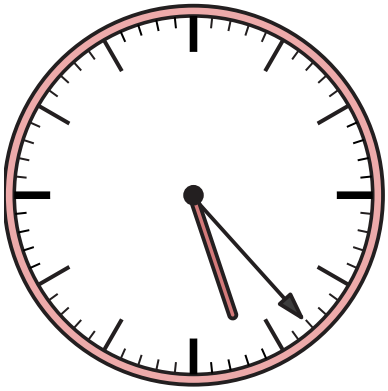

4)

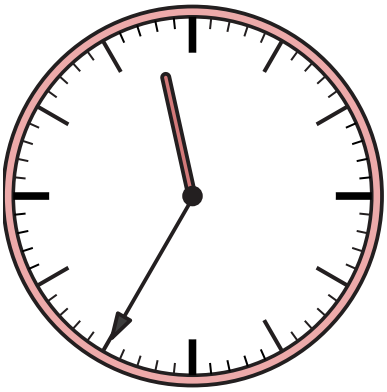

11:35

5) 4:09

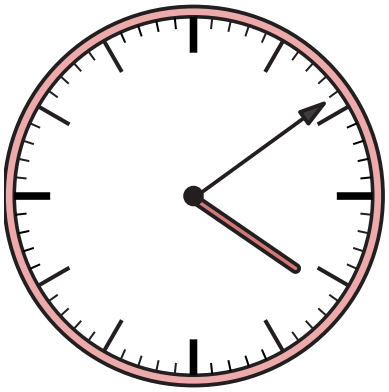

6) 9:59

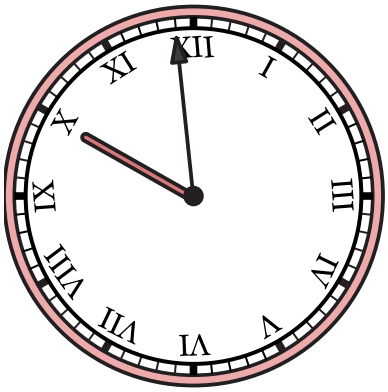

7) 4:10

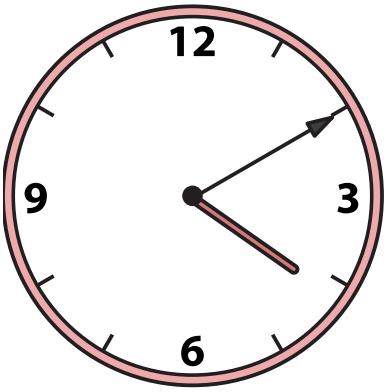

8)

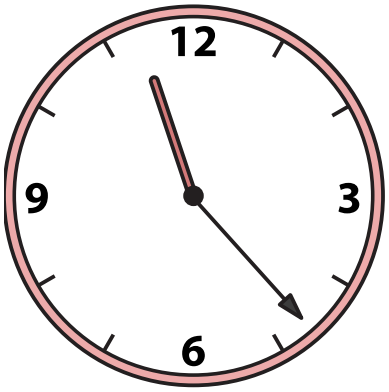

11:23

9) 4:44

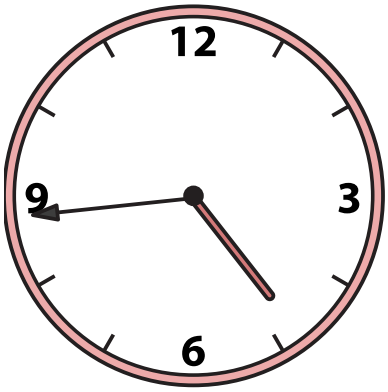