Creating Clocks Name:

Draw the hour and minute hand on the clock so it represents the time shown.

1)

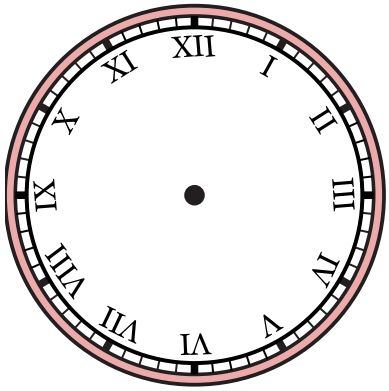

10:21

2) 1:48

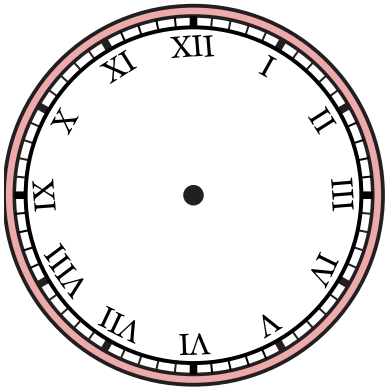

3) 6:36

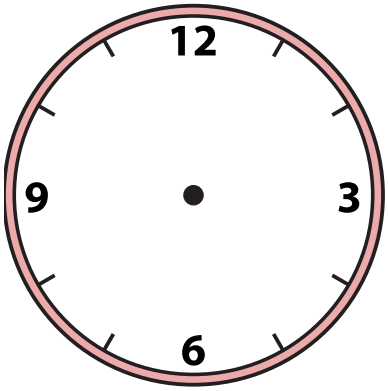

4) 5:25

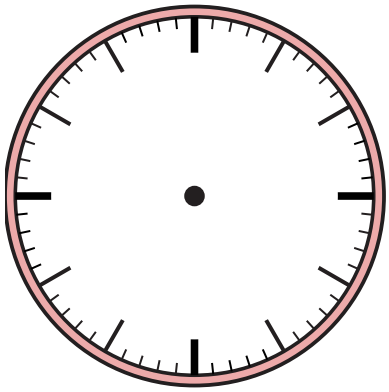

5) 7:48

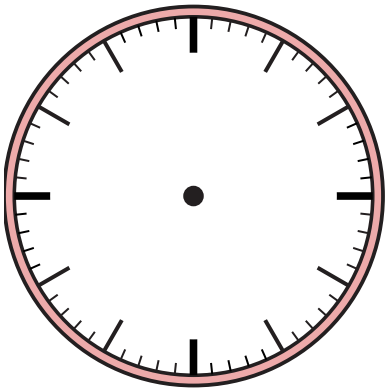

6)

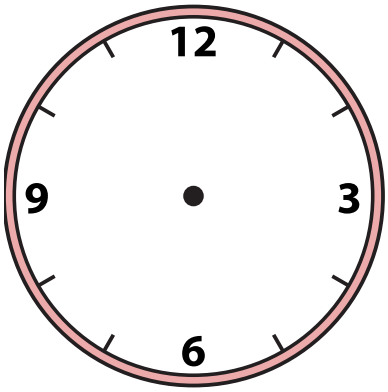

10:14

7)

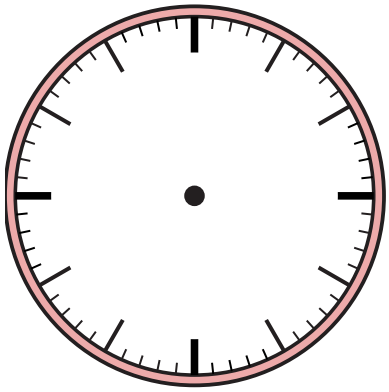

10:27

8)

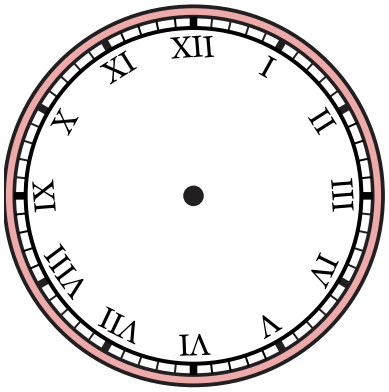

12:51

9) 9:10

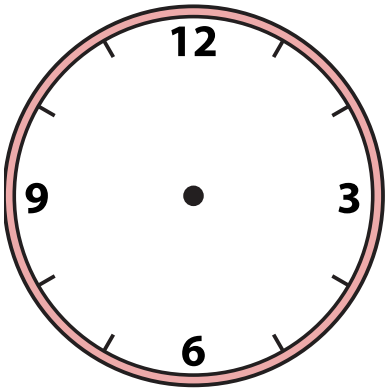

1-9	89	78	67	56	44	33	22	11	0

Draw the hour and minute hand on the clock so it represents the time shown.

1)

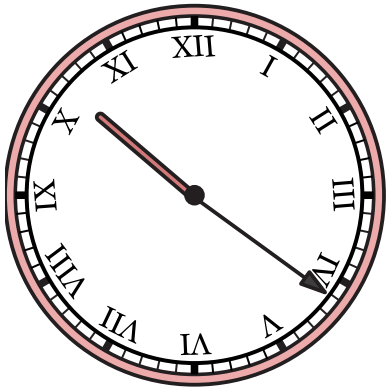

10:21

2) 1:48

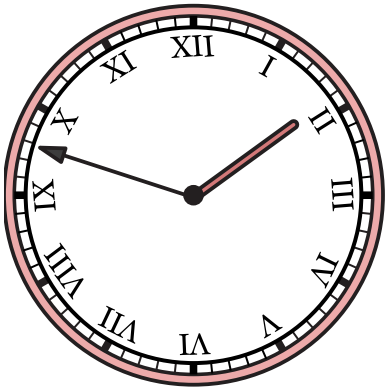

3) 6:36

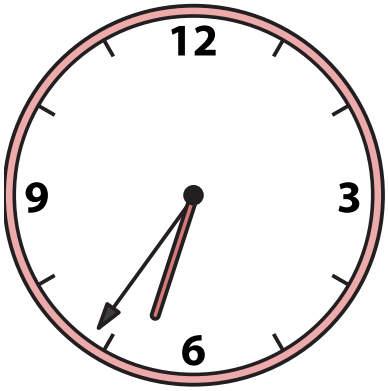

4) 5:25

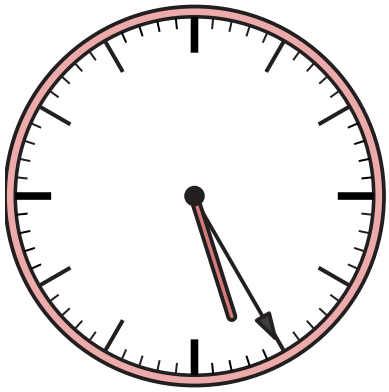

5) 7:48

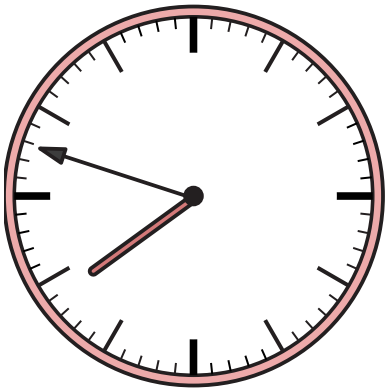

6)

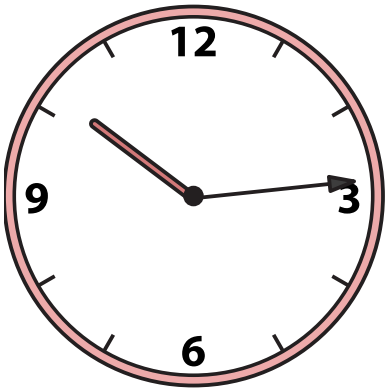

10:14

7)

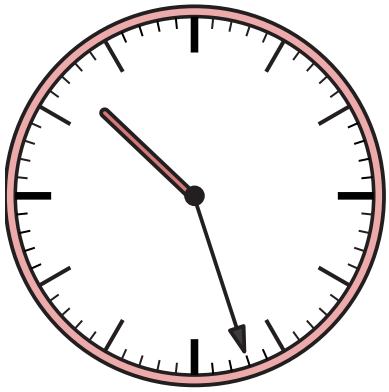

10:27

8)

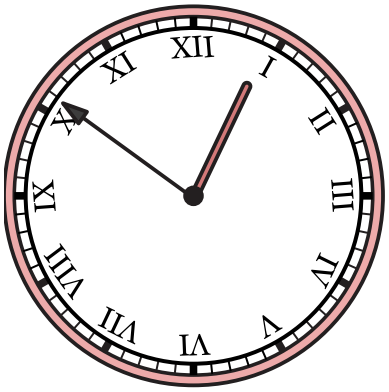

12:51

9) 9:10

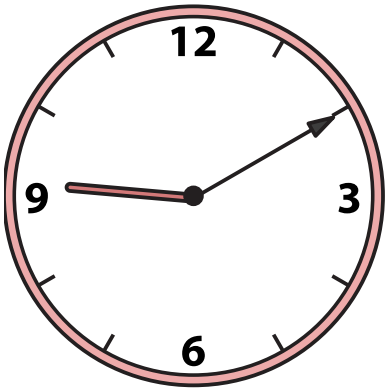

1-9	89	78	67	56	44	33	22	11	0