Creating Clocks Name:

Draw the hour and minute hand on the clock so it represents the time shown.

1) 5:30

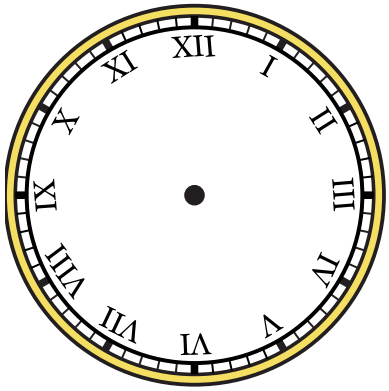

2) 7:00

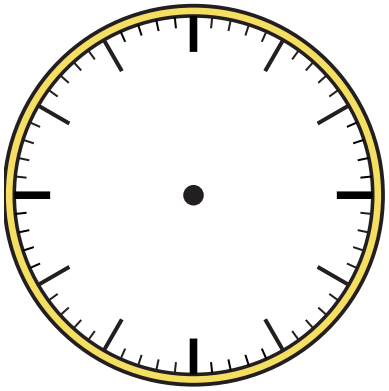

3) 8:45

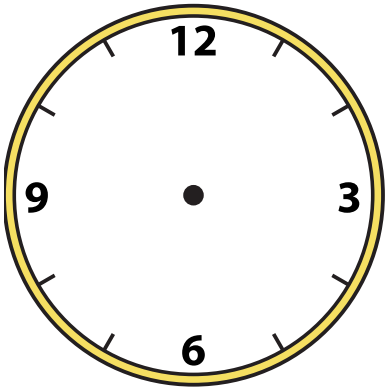

4) 3:00

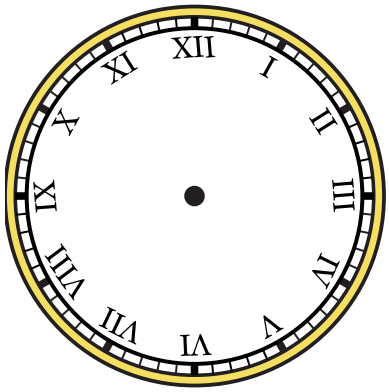

5) 2:15

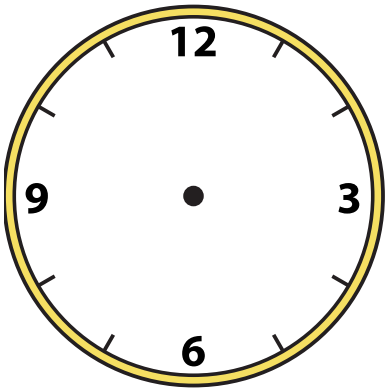

6)

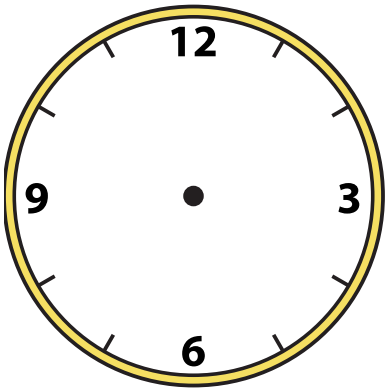

12:30

7) 2:45

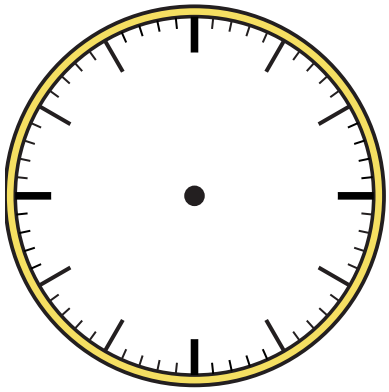

8) 4:15

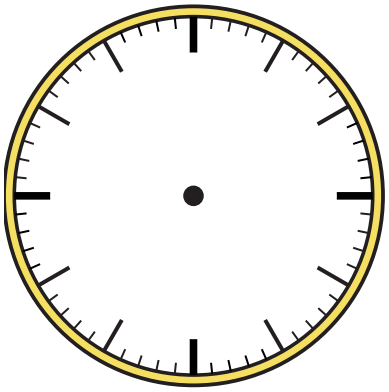

9) 9:00

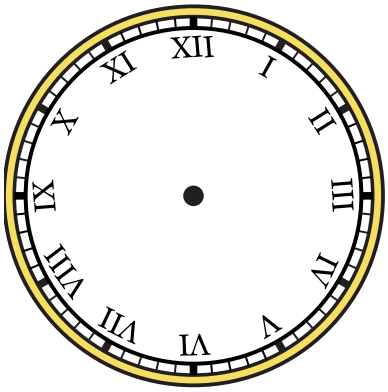

Creating Clocks Name: **Answer Key**

Draw the hour and minute hand on the clock so it represents the time shown.

1) 5:30

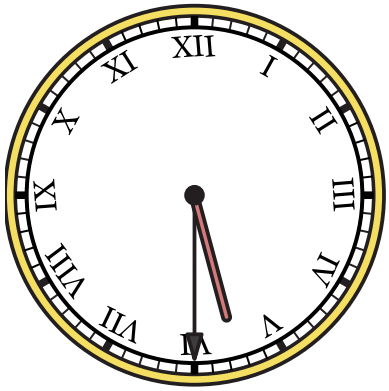

2) 7:00

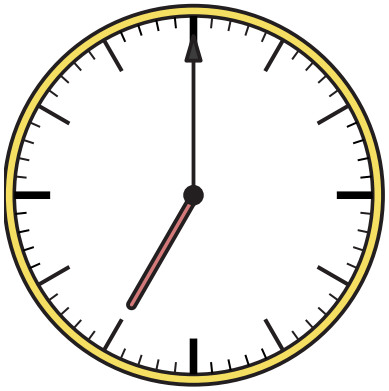

3) 8:45

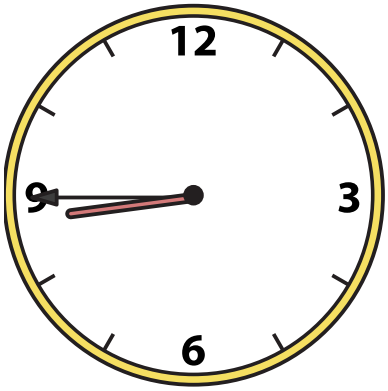

4) 3:00

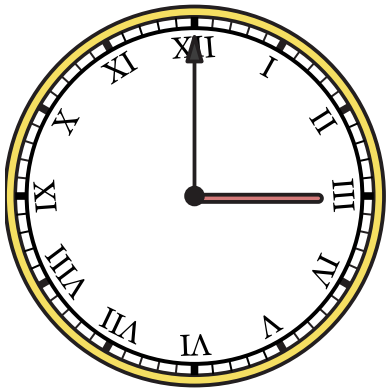

5) 2:15

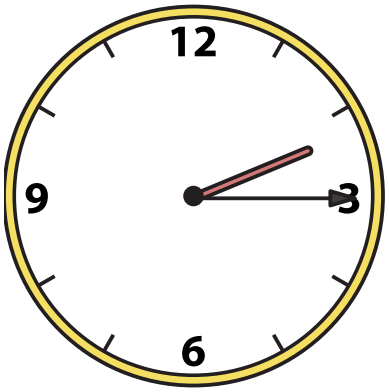

6)

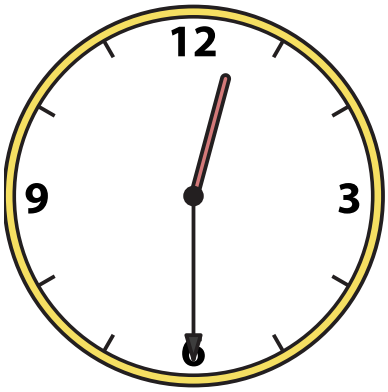

12:30

7) 2:45

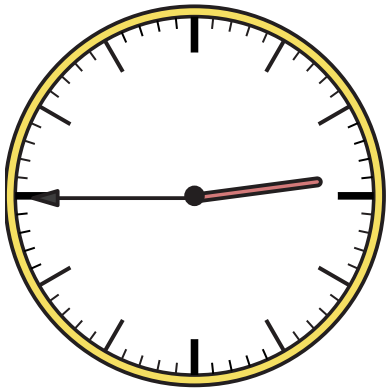

8) 4:15

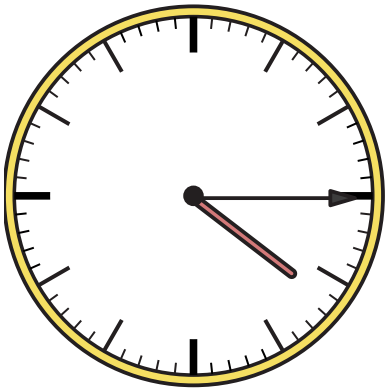

9) 9:00

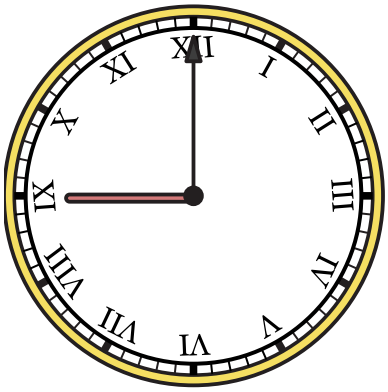