Basic Probability Name:

Use each diagram to solve the problems.

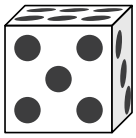

1) If you were to roll the dice one time what is the probability it will land on a 5?

2) If you were to roll the dice one time, what is the probability of it landing on an odd number?

3) If you were to roll the dice one time what is the probability it will NOT land on a 1?

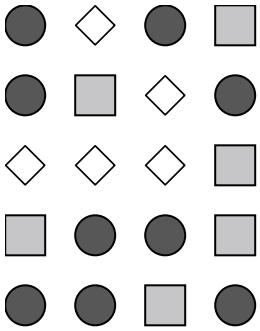

4) If you were to select 1 shape at random from the array, what shape do you have the greatest probability of selecting?

5) Which shape has a 25.00% chance (5 out of 20) of being selected?

6) If you were to select 1 shape at random from the array, what is the probability it will be a square?

7) How many shapes are there total in the array?

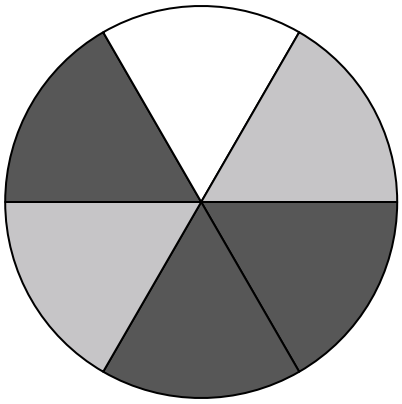

8) If you spun the spinner 1 time, what is the probability it would land on a gray piece?

9) How many pieces are there total in the spinner?

10) If you spun the spinner 1 time, what is the probability it would land on a black piece?

11) If you spun the spinner 1 time, what is the probability it would land on a white piece?

12) If you spun the spinner 1 time, what is the probability of landing on either a gray piece or a black piece?

Answers

1. _____
2. _____
3. _____
4. _____
5. _____
6. _____
7. _____
8. _____
9. _____
10. _____
11. _____
12. _____

1-10	92	83	75	67	58	50	42	33	25	17
11-12	8	0								

Basic Probability

Name: **Answer Key**

Use each diagram to solve the problems.

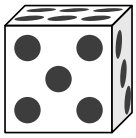

1) If you were to roll the dice one time what is the probability it will land on a 5?

2) If you were to roll the dice one time, what is the probability of it landing on an odd number?

3) If you were to roll the dice one time what is the probability it will NOT land on a 1?

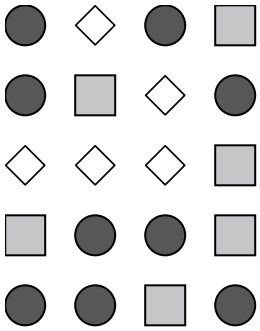

4) If you were to select 1 shape at random from the array, what shape do you have the greatest probability of selecting?

5) Which shape has a 25.00% chance (5 out of 20) of being selected?

6) If you were to select 1 shape at random from the array, what is the probability it will be a square?

7) How many shapes are there total in the array?

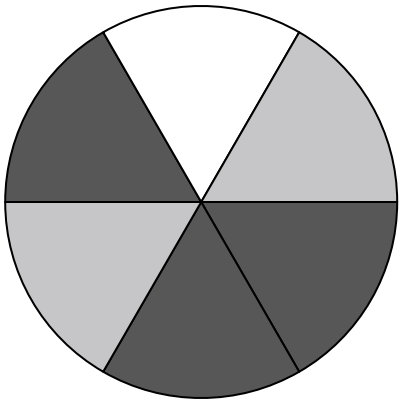

8) If you spun the spinner 1 time, what is the probability it would land on a gray piece?

9) How many pieces are there total in the spinner?

10) If you spun the spinner 1 time, what is the probability it would land on a black piece?

11) If you spun the spinner 1 time, what is the probability it would land on a white piece?

12) If you spun the spinner 1 time, what is the probability of landing on either a gray piece or a black piece?

Answers

1. **1 out of 6**
2. **3 out of 6**
3. **5 out of 6**
4. **diamond**
5. **diamond**
6. **6 out of 20**
7. **20**
8. **2 out of 6**
9. **6**
10. **3 out of 6**
11. **1 out of 6**
12. **5 out of 6**

1-10	92	83	75	67	58	50	42	33	25	17
11-12	8	0								