





Express each set as a multiplication problem.



Answers

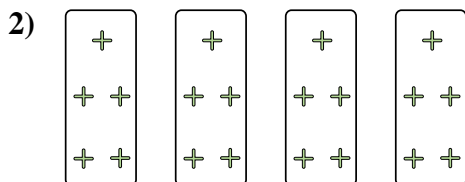
Ex. **5×8=40**



1. _____

2. _____


3. _____



4. _____

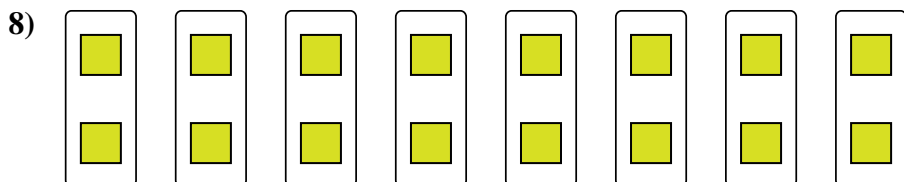

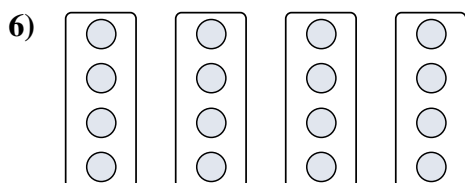
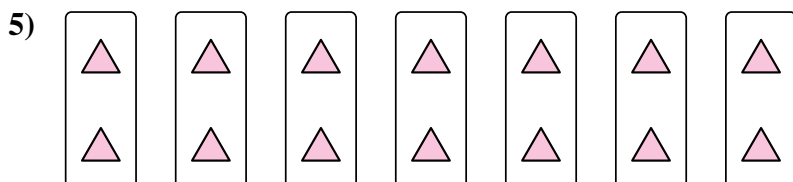
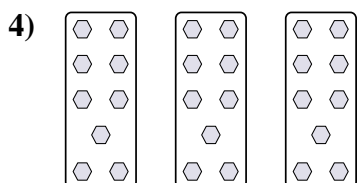
5. _____

6. _____




7. _____

8. _____






Express each set as a multiplication problem.



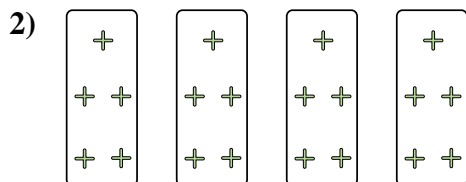
Answers

Ex. 5×8=40




1. 10×5=50

2. 4×5=20



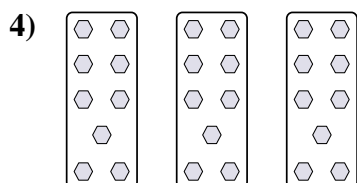
3. 2×8=16

4. 3×9=27



5. 7×2=14

6. 4×4=16



7. 2×2=4

8. 8×2=16

