Identifying Change Visually

Name:

Solve each problem.

1) Maria spent $7.04 on a movie ticket. She gave the cashier a twenty dollar bill. How much change should she get back?

A. 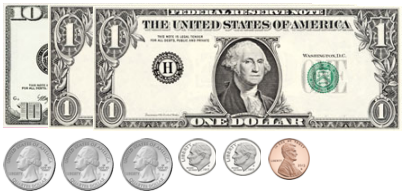

B. 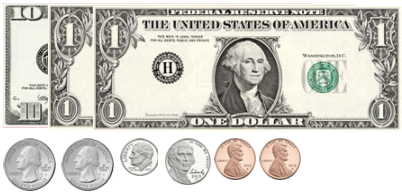

C. 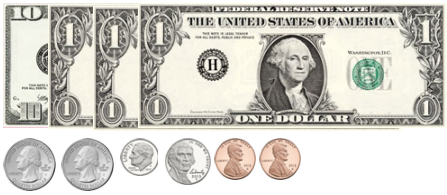

D. 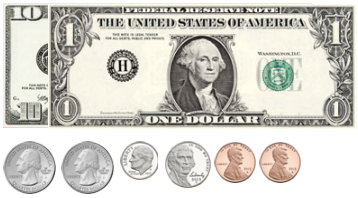

2) Cody bought $4.83 worth of groceries. He gave the cashier a ten dollar bill. How much change should he get back?

A. 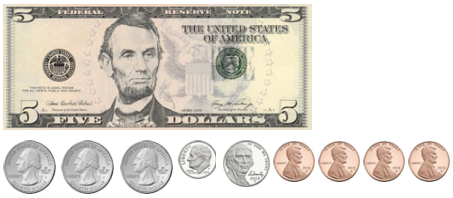

B. 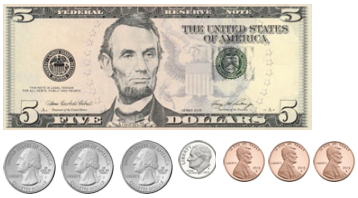

C. 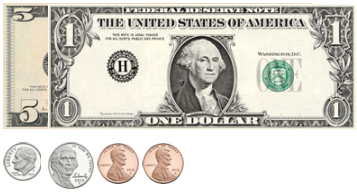

D. 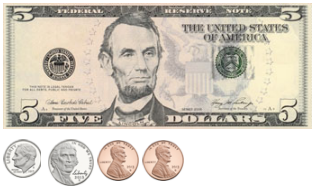

3) Ned spent $8.38 buying some new toys. He bought them using a twenty dollar bill. How much change should he get back?

A. 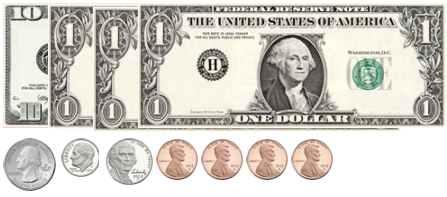

B. 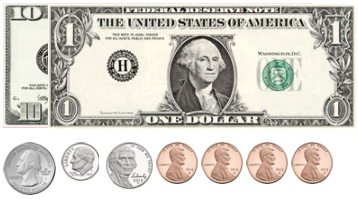

C. 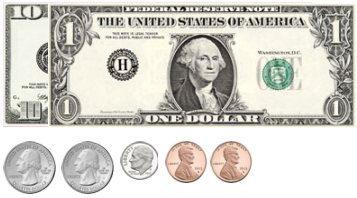

D. 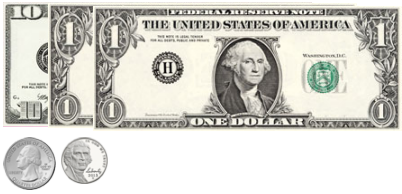

Answers

1. _____

2. _____

3. _____

Solve each problem.

1) Maria spent $7.04 on a movie ticket. She gave the cashier a twenty dollar bill. How much change should she get back?

A. 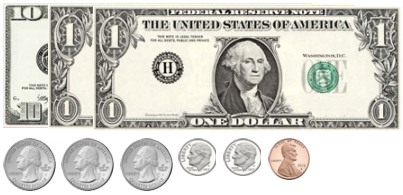

B. 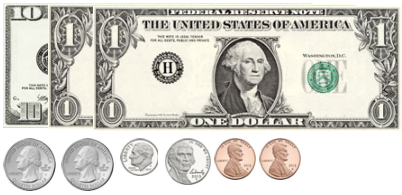

C. 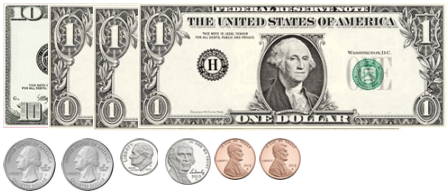

D. 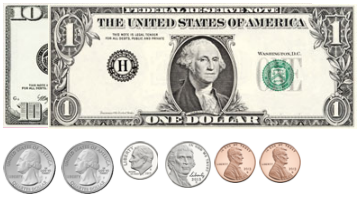

2) Cody bought $4.83 worth of groceries. He gave the cashier a ten dollar bill. How much change should he get back?

A. 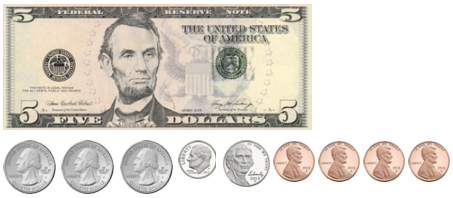

B. 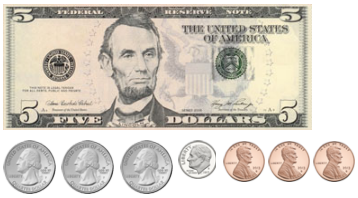

C. 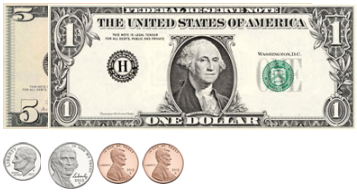

D. 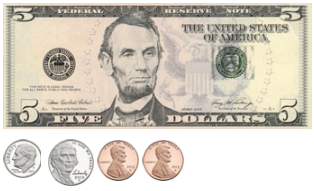

3) Ned spent $8.38 buying some new toys. He bought them using a twenty dollar bill. How much change should he get back?

A. 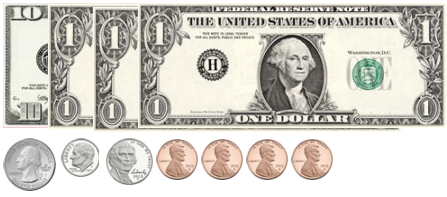

B. 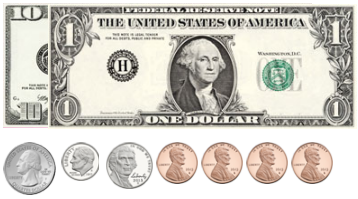

C. 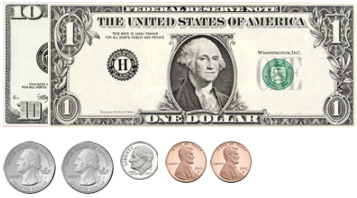

D. 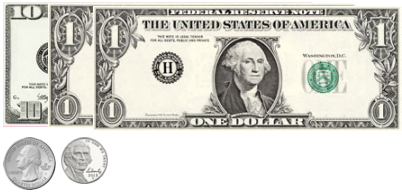

Answers

1. A
2. D
3. C